Compare Numbers (Comparing numbers up to 10)
Quiz 1

---

1) Which group has fewer?

a) 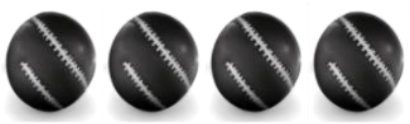

b) 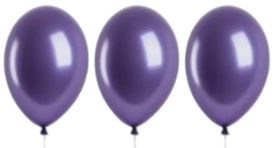

---

2) Which group has more?

a) 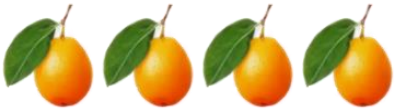

b) 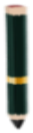

---

3) Which group has more?

a) 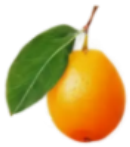

b) 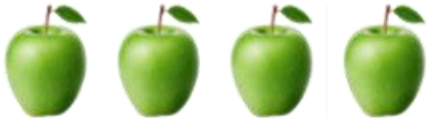

---

4) Which group has fewer?

a) 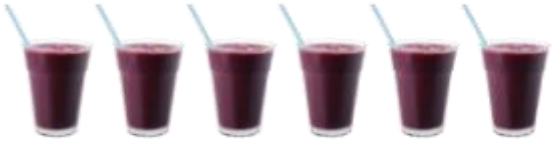

b) 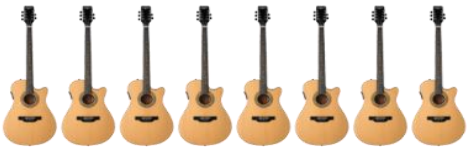

---

5) Which group has more?

a) 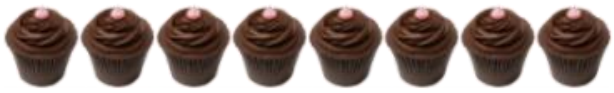

b) 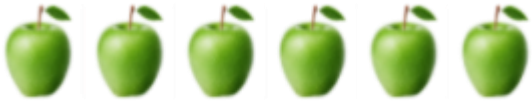

---

6) Which group has fewer?

a)

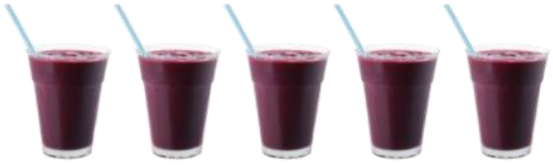

b)

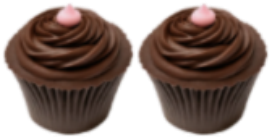

---

7) Which group has fewer?

a)

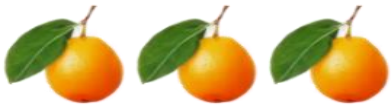

b)

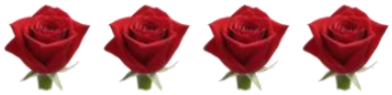

---

8) Which group has more?

a)

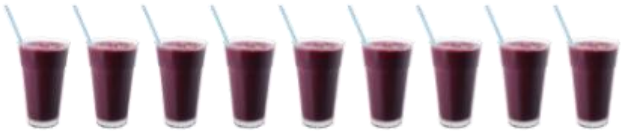

b)

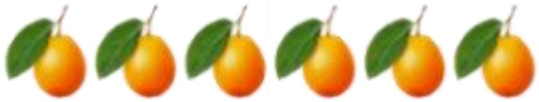

---

9) Which group has fewer?

a)

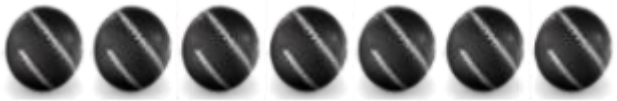

b)

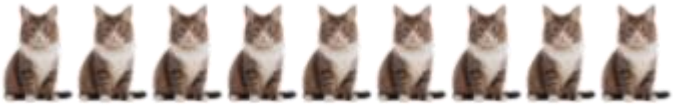

---

10) Which group has more?

a)

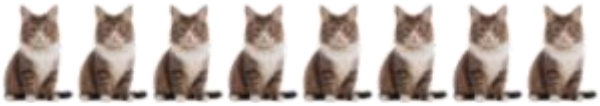

b)

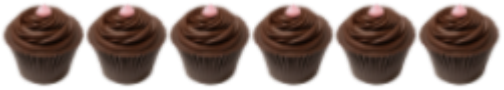

Take This Quiz Online:

Compare Numbers (Comparing numbers up to 10)

Quiz 2

---

1) Which group has more?

a)

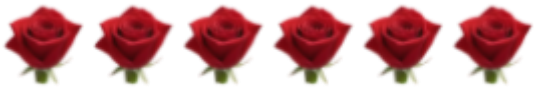

b)

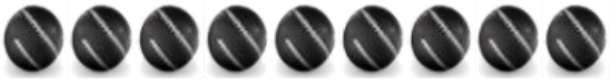

---

2) Which group has more?

a)

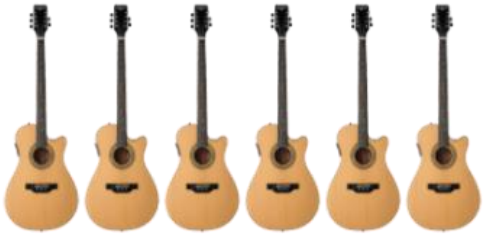

b)

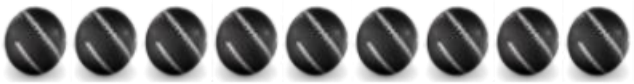

---

3) Which group has more?

a)

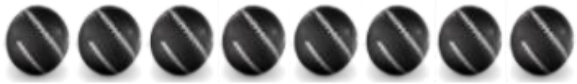

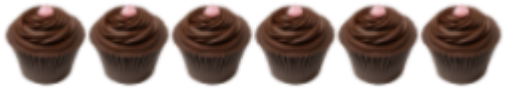

b)

---

4) Which group has more?

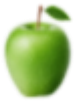

a)

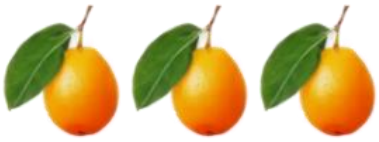

b)

---

5) Which group has more?

a)

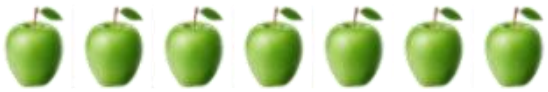

b)

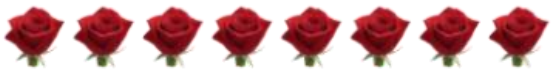

---

6) Which group has fewer?

a) 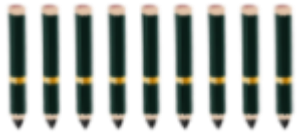

b) 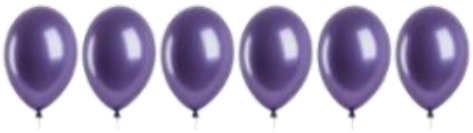

---

7) Which group has more?

a) 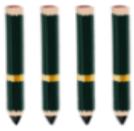

b) 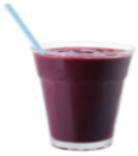

---

8) Which group has fewer?

a) 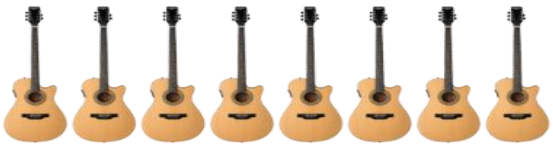

b) 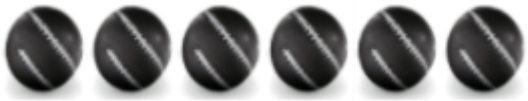

---

9) Which group has more?

a) 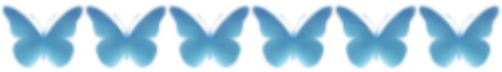

b) 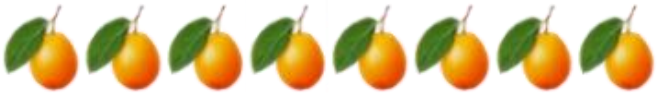

---

10) Which group has more?

a) 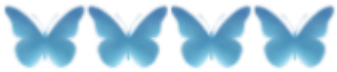

b) 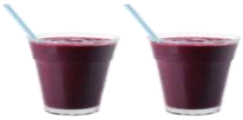

Take This Quiz Online:

Compare Numbers (Comparing numbers up to 10)
Quiz 3

---

1) Which group has fewer?

a)

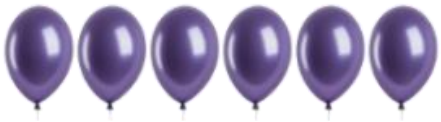

b)

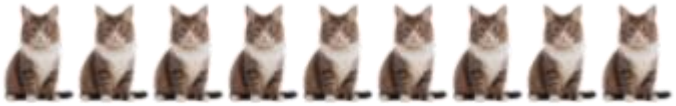

---

2) Which group has fewer?

a)

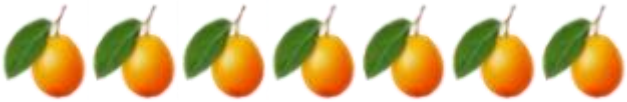

b)

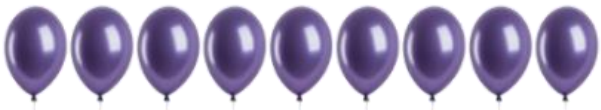

---

3) Which group has fewer?

a)

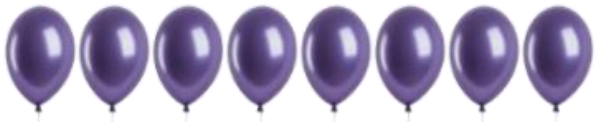

b)

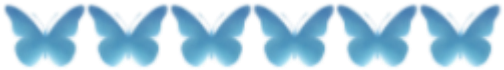

---

4) Which group has fewer?

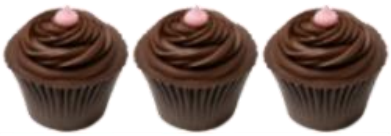

a)

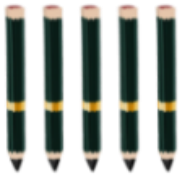

b)

---

5)

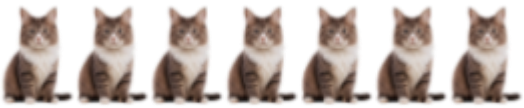

Which group has fewer?

a)

b)

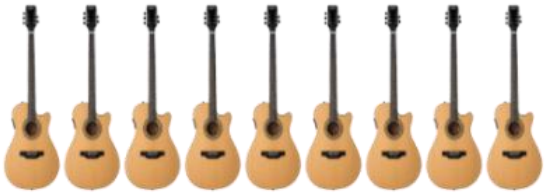

---

6) Which group has more?

a) 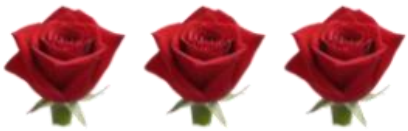

b) 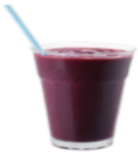

---

7) Which group has more?

a) 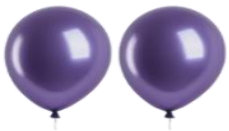

b) 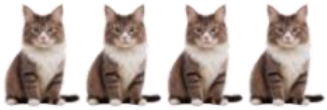

---

8) Which group has more?

a) 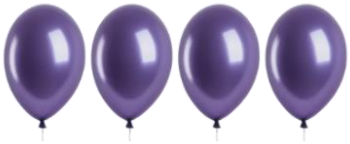

b) 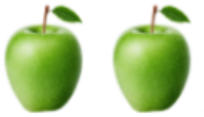

---

9) Which group has fewer?

a) 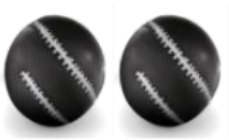

b) 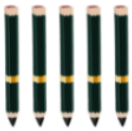

---

10) Which group has more?

a) 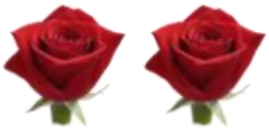

b) 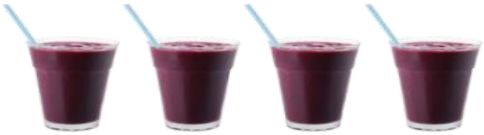

Take This Quiz Online:

Compare Numbers (Comparing numbers up to 10)

Quiz 4

---

1) Which group has more?

a) 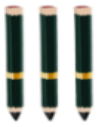

b) 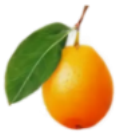

---

2) Which group has fewer?

a) 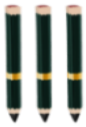

b) 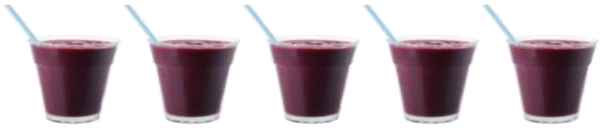

---

3) Which group has fewer?

a) 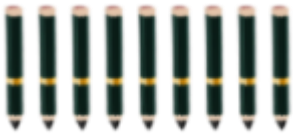

b) 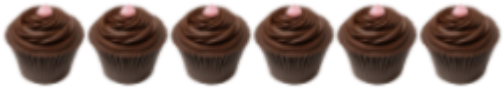

---

4) Which group has more?

a) 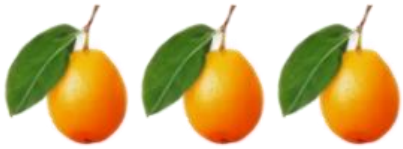

b) 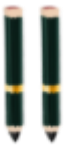

---

5) Which group has fewer?

a) 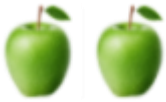

b) 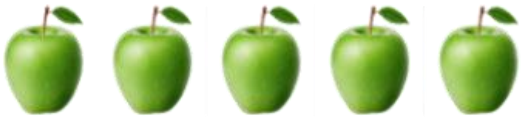

---

6) Which group has more?

a)

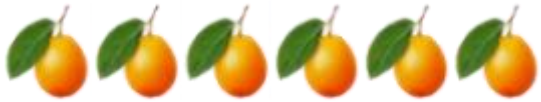

b)

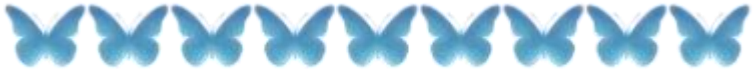

---

7) Which group has fewer?

a)

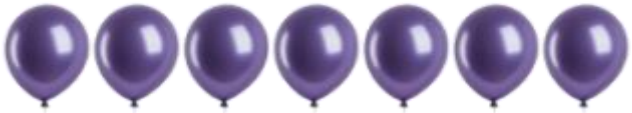

b)

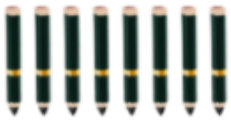

---

8)

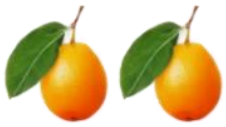

Which group has fewer?

a)

b)

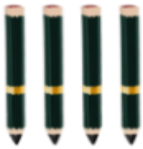

---

9) Which group has fewer?

a)

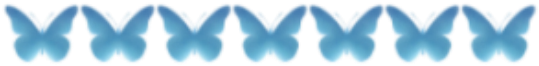

b)

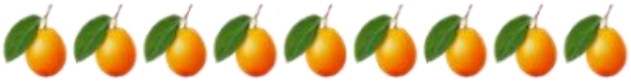

---

10)

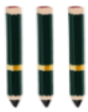

Which group has more?

a)

b)

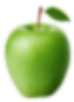

Take This Quiz Online:

Compare Numbers (Comparing numbers up to 10)
Quiz 5

---

1) Which group has more?

a) 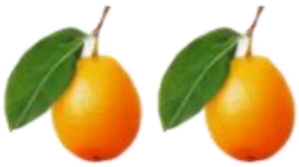

b) 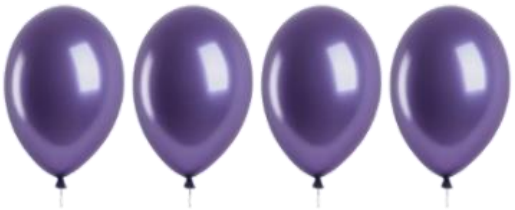

---

2) Which group has fewer?

a) 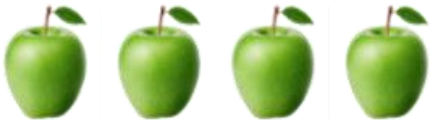

b) 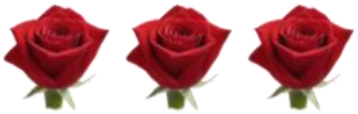

---

3) Which group has fewer?

a) 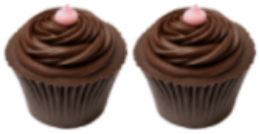

b) 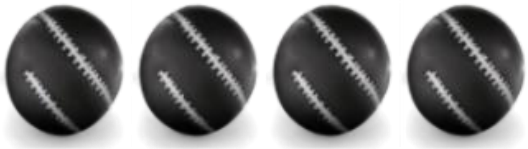

---

4) Which group has more?

a) 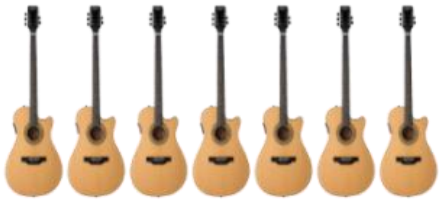

b) 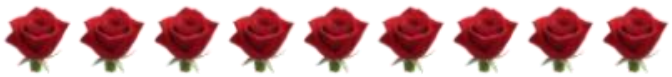

---

5) Which group has fewer?

a) 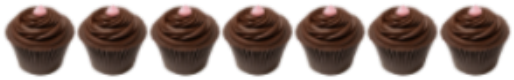

b) 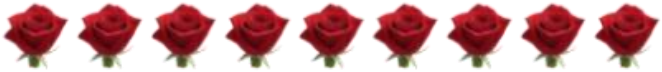

---

6) Which group has more?

a)

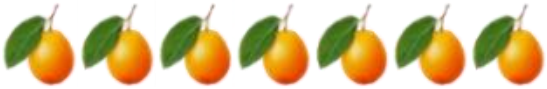

b)

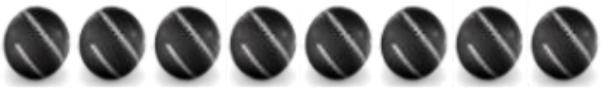

---

7)

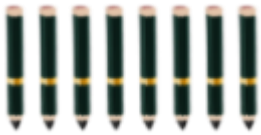

Which group has more?

a)

b)

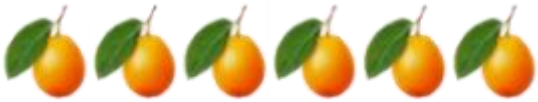

---

8) Which group has fewer?

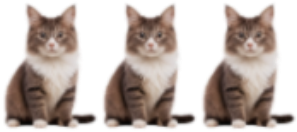

a)

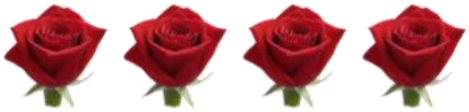

b)

---

9) Which group has fewer?

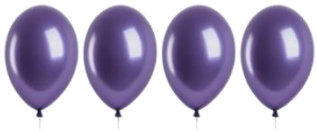

a)

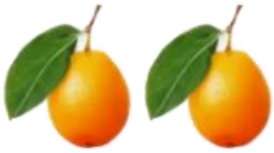

b)

---

10) Which group has more?

a)

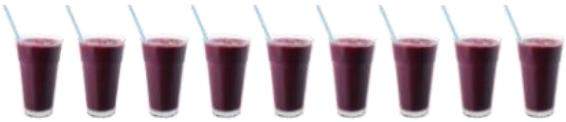

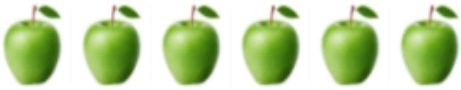

b)

Take This Quiz Online:

Compare Numbers (Comparing numbers up to 10)

Quiz 6

---

1) Which group has more?

a) 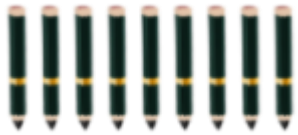

b) 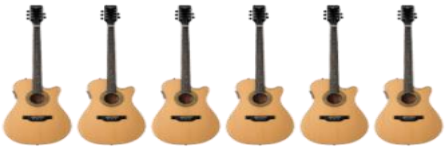

---

2) Which group has fewer?

a) 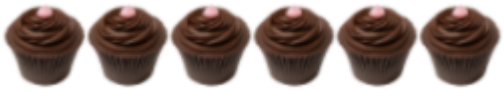

b) 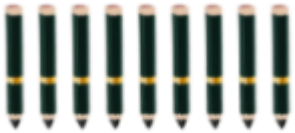

---

3) Which group has fewer?

a) 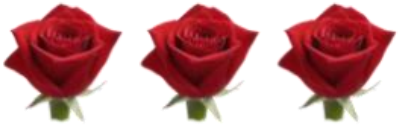

b) 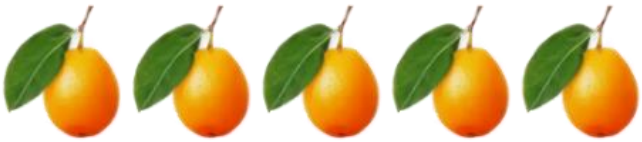

---

4) Which group has fewer?

a) 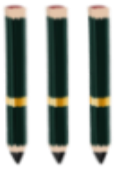

b) 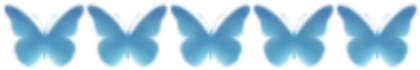

---

5) Which group has fewer?

a) 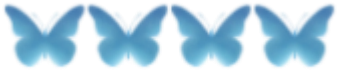

b) 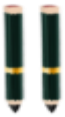

---

6) Which group has fewer?

a) 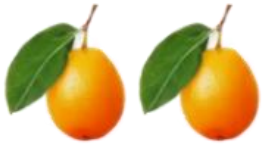

b) 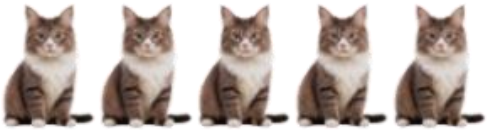

---

7) Which group has fewer?

a) 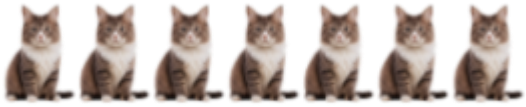

b) 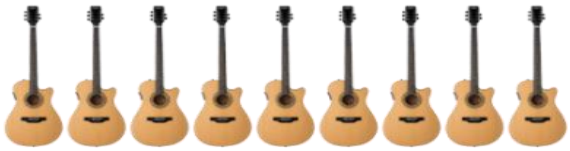

---

8) Which group has fewer?

a) 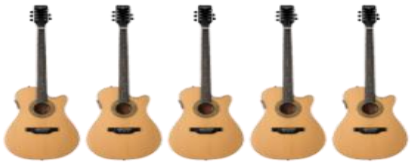

b) 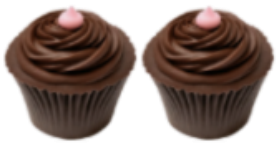

---

9) Which group has more?

a) 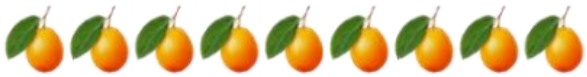

b) 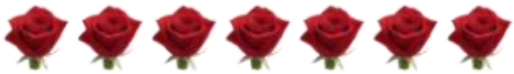

---

10) Which group has more?

a) 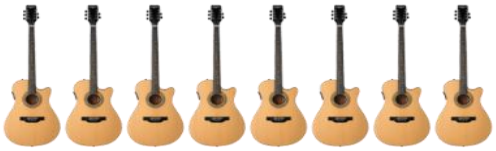

b) 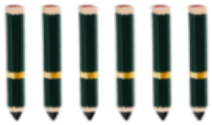

Take This Quiz Online:

Compare Numbers (Comparing numbers up to 10)
Quiz 7

---

1) Which group has more?

a) 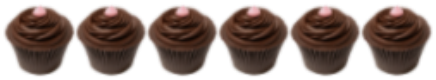

b) 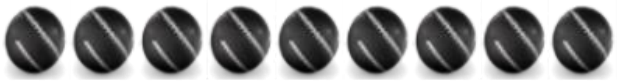

---

2) Which group has fewer?

a) 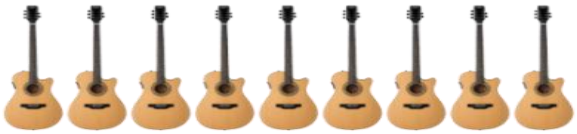

b) 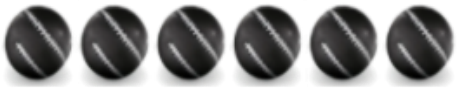

---

3) Which group has more?

a) 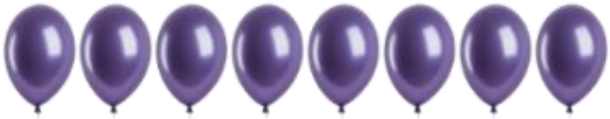

b) 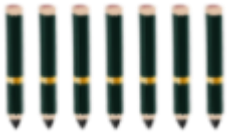

---

4) Which group has fewer?

a) 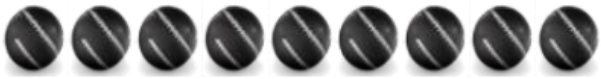

b) 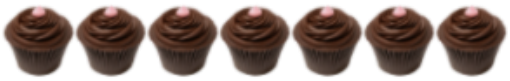

---

5) Which group has fewer?

a) 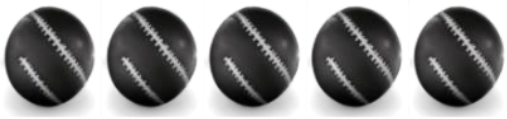

b) 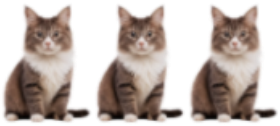

---

6) Which group has more?

a) 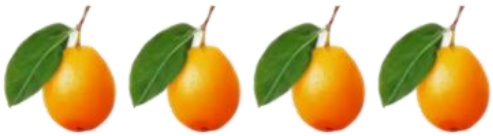

b) 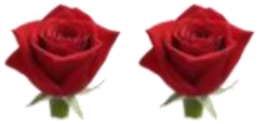

---

7) Which group has fewer?

a) 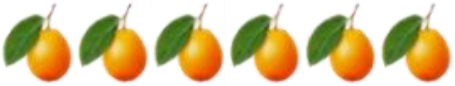

b) 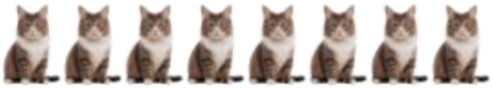

---

8) Which group has fewer?

a) 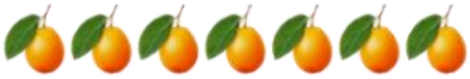

b) 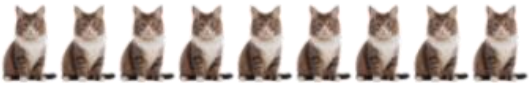

---

9) Which group has more?

a) 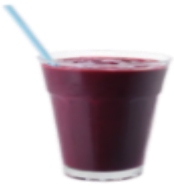

b) 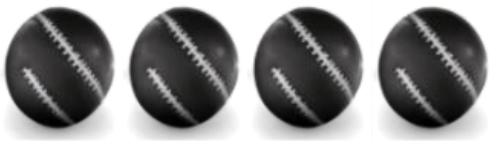

---

10) Which group has more?

a) 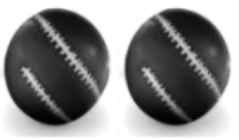

b) 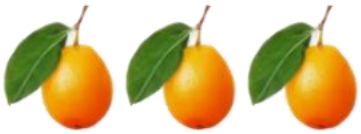

Take This Quiz Online: 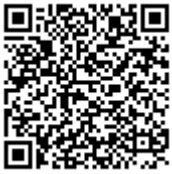

Compare Numbers (Comparing numbers up to 10)
Quiz 8

---

1) Which group has more?

a) 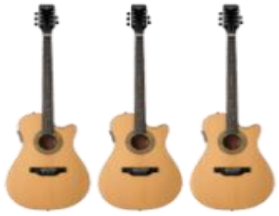

b) 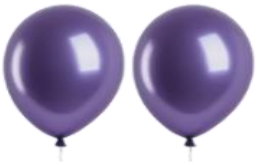

---

2) Which group has fewer?

a) 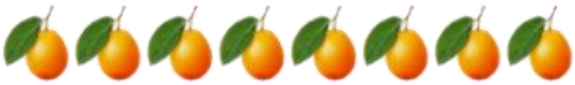

b) 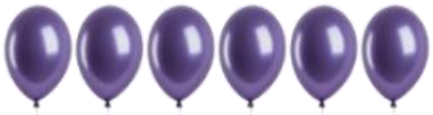

---

3) Which group has fewer?

a) 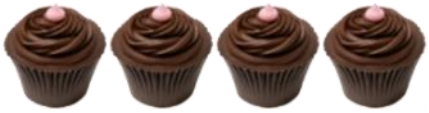

b) 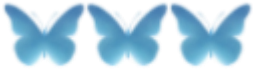

---

4) Which group has more?

a) 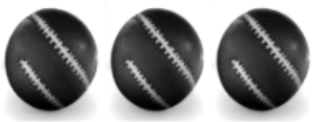

b) 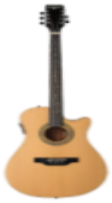

---

5) Which group has more?

a) 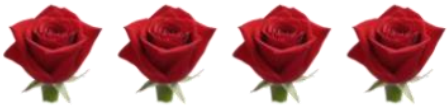

b) 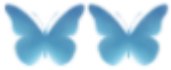

---

6) Which group has more?

a)

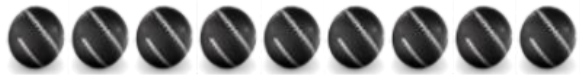

b)

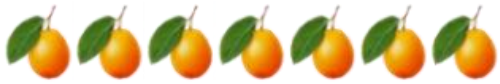

---

7) Which group has fewer?

a)

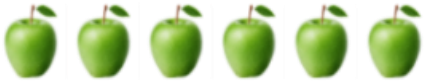

b)

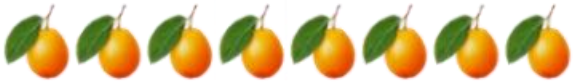

---

8) Which group has more?

a)

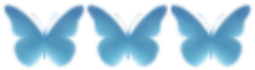

b)

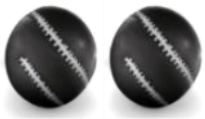

---

9) Which group has fewer?

a)

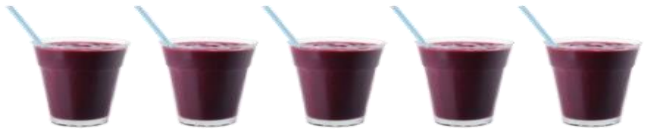

b)

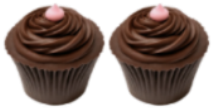

---

10) Which group has fewer?

a)

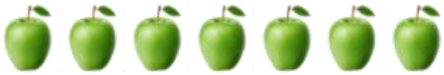

b)

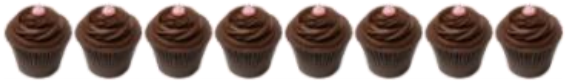

Take This Quiz Online:

Compare Numbers (Comparing numbers up to 10)

Quiz 1 Answers:
1) b
2) a
3) b
4) a
5) a
6) b
7) a
8) a
9) a
10) a

Quiz 2 Answers:
1) b
2) b
3) a
4) b
5) b
6) b
7) a
8) b
9) b
10) a

Quiz 3 Answers:
1) a
2) a
3) b
4) a
5) a
6) a
7) b
8) a
9) a
10) b

Quiz 4 Answers:
1) a
2) a
3) b
4) a
5) a
6) b
7) a
8) a
9) a
10) a

Quiz 5 Answers:
1) b
2) b
3) a
4) b
5) a
6) b
7) a
8) a
9) b
10) a

Quiz 6 Answers:
1) a
2) a
3) a
4) a
5) b
6) a
7) a
8) b
9) a
10) a

Quiz 7 Answers:
1) b
2) b
3) a
4) b
5) b
6) a
7) a
8) a
9) b
10) b

Quiz 8 Answers:
1) a
2) b
3) b
4) a
5) a
6) a
7) a
8) a
9) b
10) a

Take This Quiz Online: