a-quiz.com

Compare Numbers (Comparing how many more or fewer Quiz)

Quiz 1

---

1)

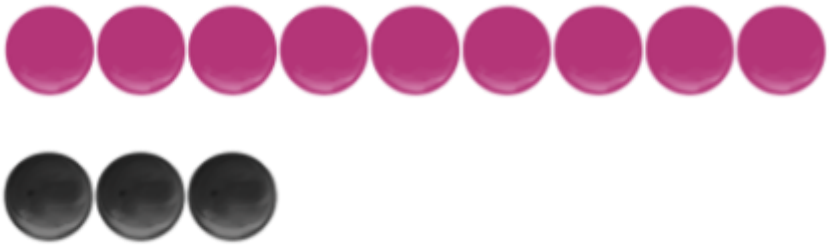

How many fewer marbles does the second group have?

The answer is: _____

---

2)

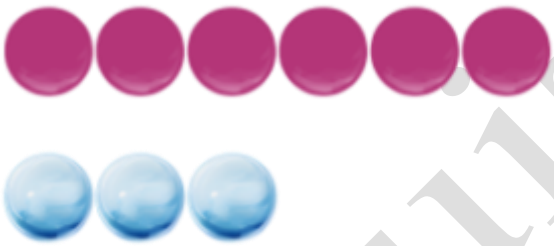

How many fewer marbles does the second group have?

The answer is: _____

---

3)

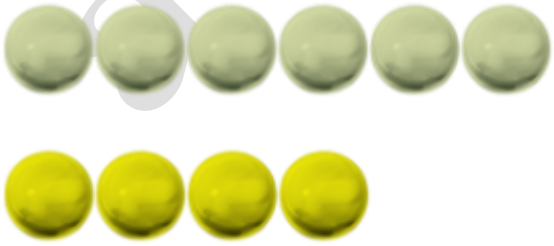

How many more marbles does the first group have?

The answer is: _____

---

a-quiz.com

4)

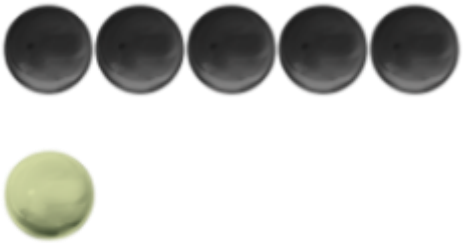

How many fewer marbles does the second group have?

The answer is: _____

---

5)

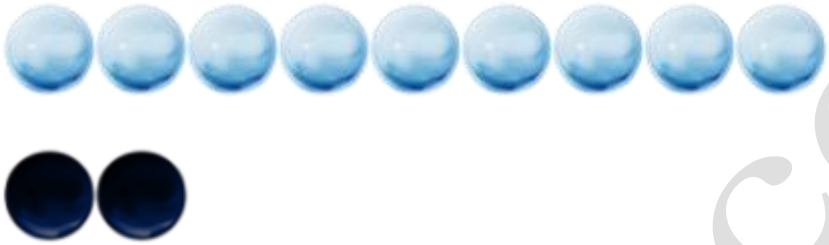

How many fewer marbles does the second group have?

The answer is: _____

---

6)

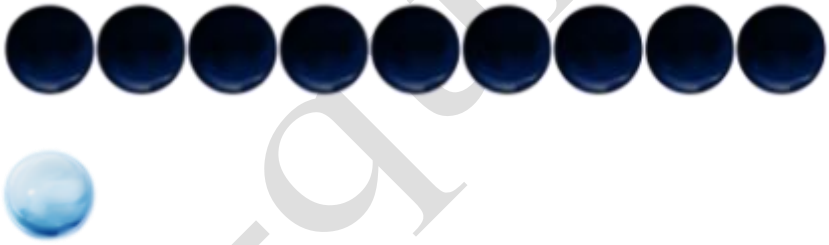

How many fewer marbles does the second group have?

The answer is: _____

---

7)

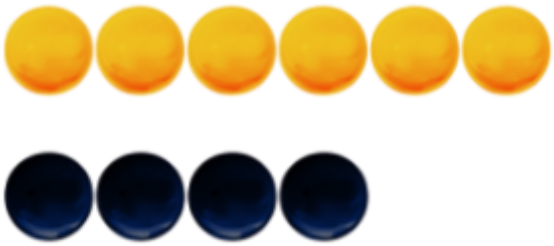

How many fewer marbles does the second group have?

The answer is: _____

---

a-quiz.com

8)

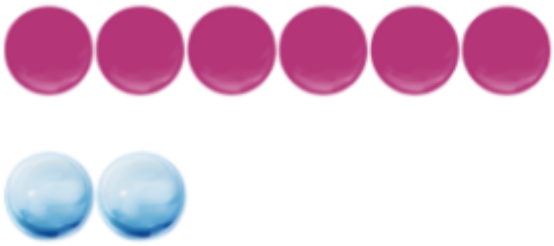

How many more marbles does the first group have?

The answer is: _____

---

9)

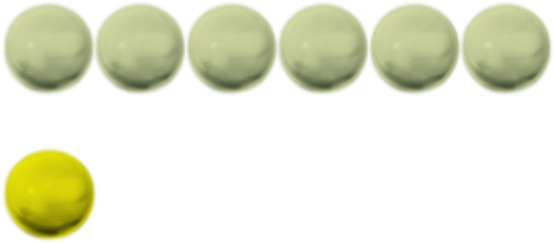

How many fewer marbles does the second group have?

The answer is: _____

---

10)

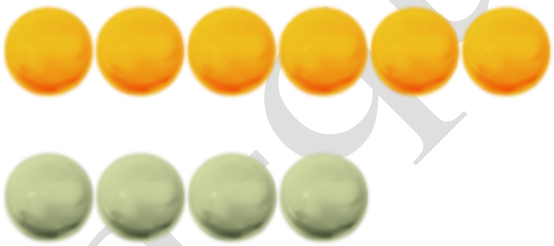

How many fewer marbles does the second group have?

The answer is: _____

---

a-quiz.com

Take This Quiz Online:

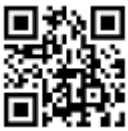

a-quiz.com

a-quiz.com

Compare Numbers (Comparing how many more or fewer Quiz)

Quiz 2

---

1)

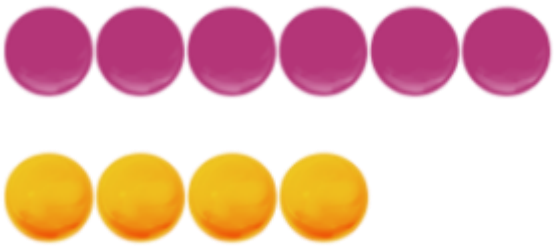

How many fewer marbles does the second group have?

The answer is: _____

---

2)

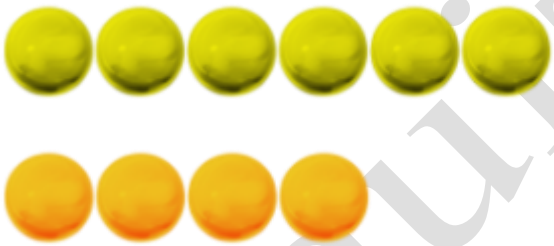

How many more marbles does the first group have?

The answer is: _____

---

3)

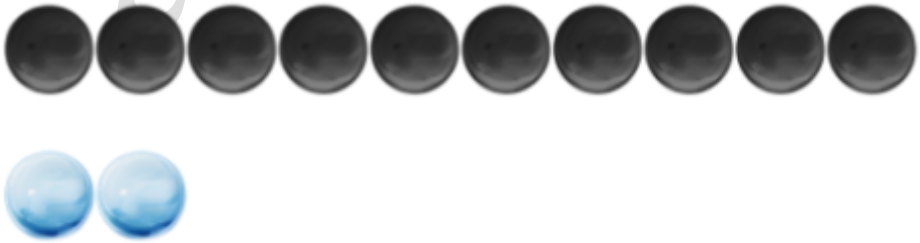

How many more marbles does the first group have?

The answer is: _____

---

a-quiz.com

4)

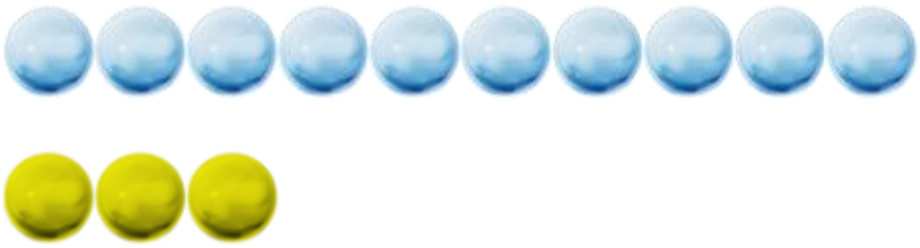

How many more marbles does the first group have?

The answer is: _____

---

5)

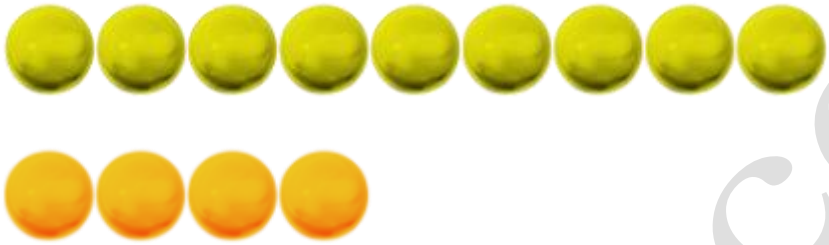

How many fewer marbles does the second group have?

The answer is: _____

---

6)

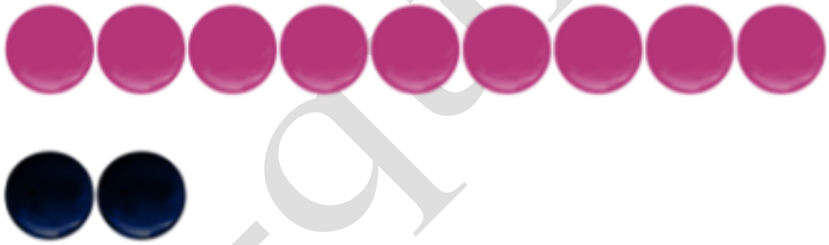

How many more marbles does the first group have?

The answer is: _____

---

7)

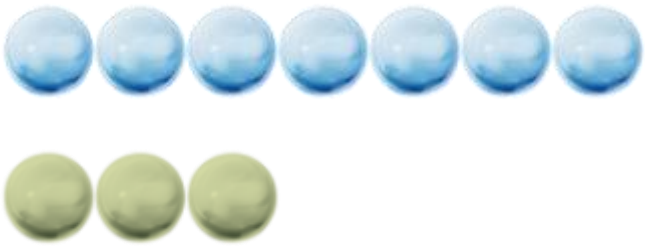

How many fewer marbles does the second group have?

The answer is: _____

---

a-quiz.com

8)

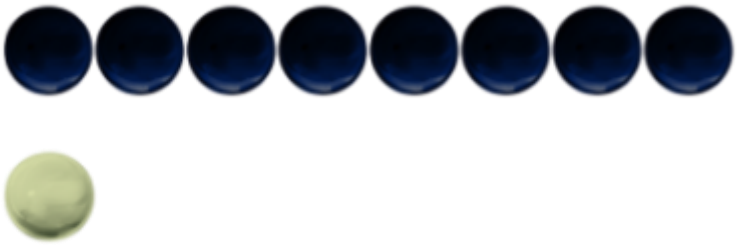

How many more marbles does the first group have?

The answer is: _____

---

9)

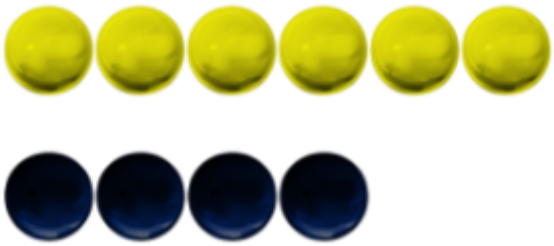

How many fewer marbles does the second group have?

The answer is: _____

---

10)

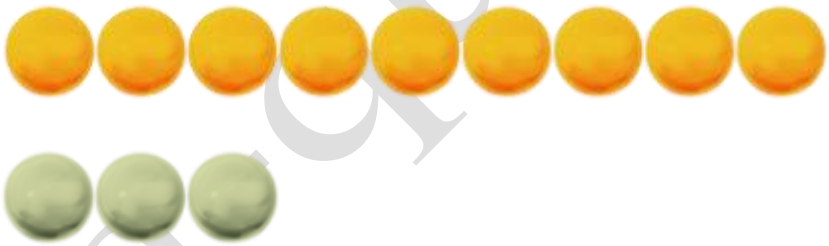

How many more marbles does the first group have?

The answer is: _____

---

a-quiz.com

Take This Quiz Online:

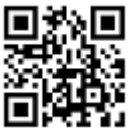

a-quiz.com

a-quiz.com

Compare Numbers (Comparing how many more or fewer Quiz)

Quiz 3

---

1)

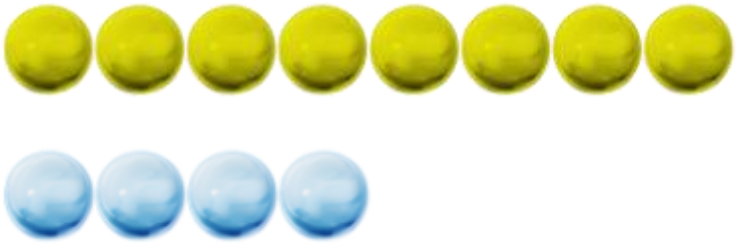

How many fewer marbles does the second group have?

The answer is: _____

---

2)

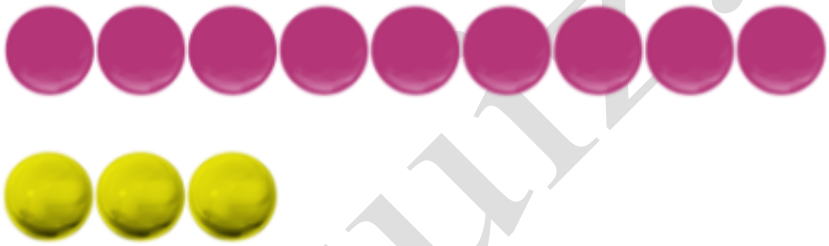

How many more marbles does the first group have?

The answer is: _____

---

3)

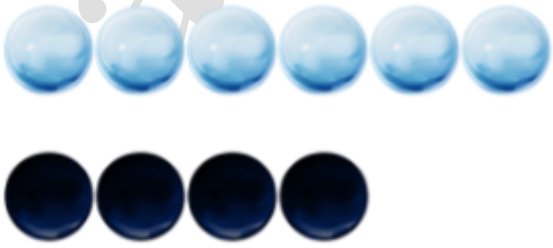

How many fewer marbles does the second group have?

The answer is: _____

---

a-quiz.com

4)

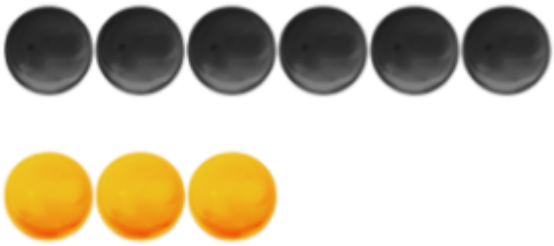

How many more marbles does the first group have?

The answer is: _____

---

5)

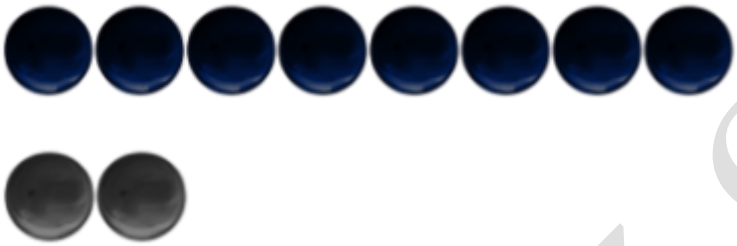

How many fewer marbles does the second group have?

The answer is: _____

---

6)

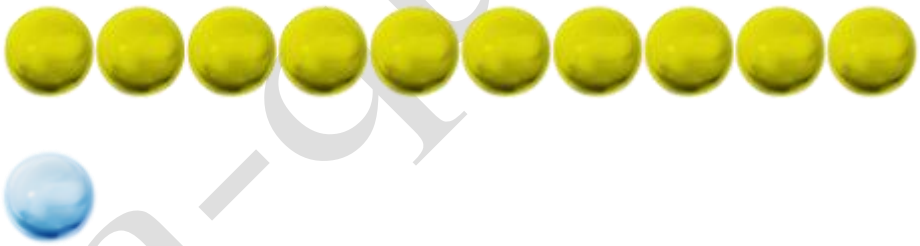

How many fewer marbles does the second group have?

The answer is: _____

---

7)

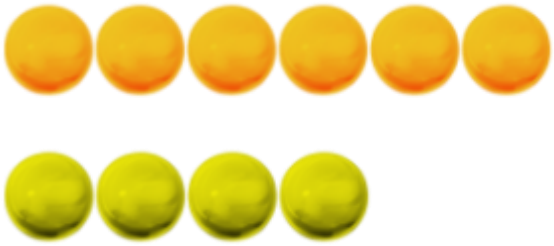

How many more marbles does the first group have?

The answer is: _____

a-quiz.com

8)

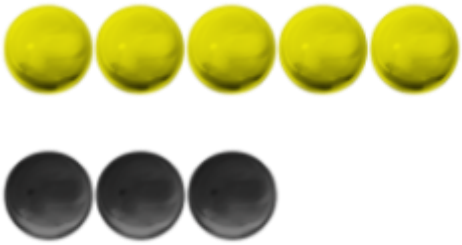

How many fewer marbles does the second group have?

The answer is: _____

9)

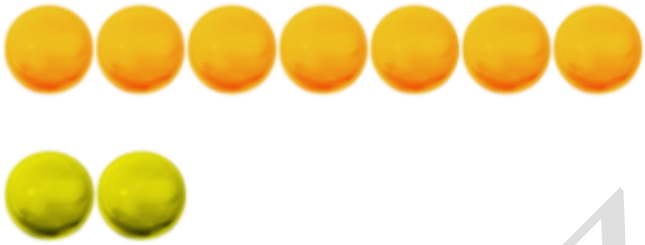

How many fewer marbles does the second group have?

The answer is: _____

10)

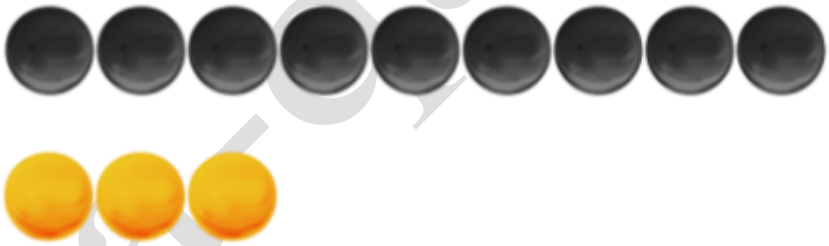

How many more marbles does the first group have?

The answer is: _____

a-quiz.com

Take This Quiz Online:

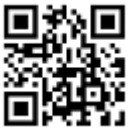

a-quiz.com

Compare Numbers (Comparing how many more or fewer Quiz)

Quiz 4

---

1)

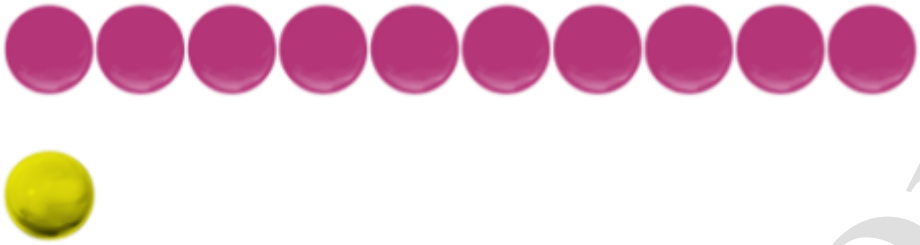

How many more marbles does the first group have?

The answer is: _____

---

2)

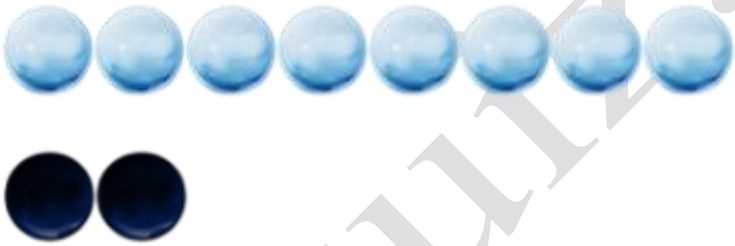

How many fewer marbles does the second group have?

The answer is: _____

---

3)

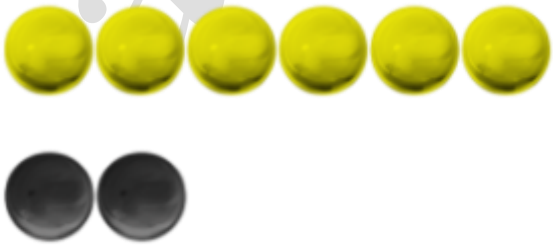

How many fewer marbles does the second group have?

The answer is: _____

---

a-quiz.com

4)

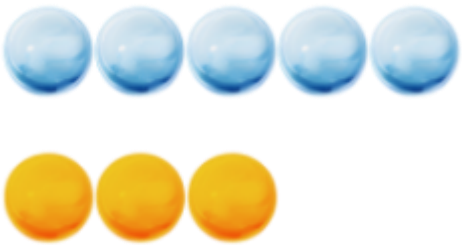

How many fewer marbles does the second group have?

The answer is: _____

---

5)

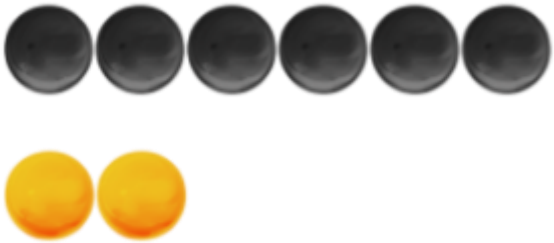

How many more marbles does the first group have?

The answer is: _____

---

6)

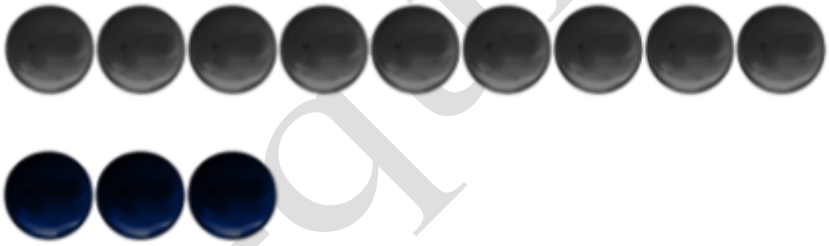

How many fewer marbles does the second group have?

The answer is: _____

---

7)

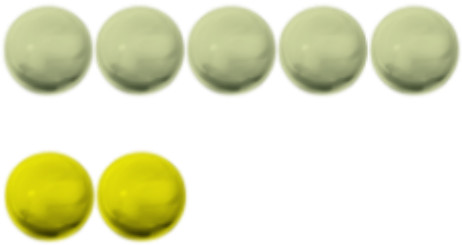

How many fewer marbles does the second group have?

The answer is: _____

---

a-quiz.com

8)

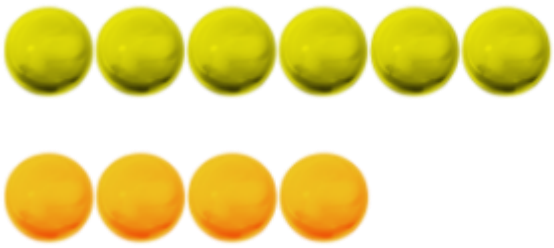

How many more marbles does the first group have?

The answer is: _____

---

9)

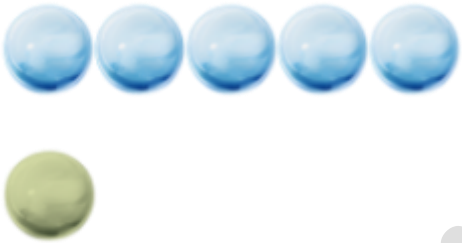

How many more marbles does the first group have?

The answer is: _____

---

10)

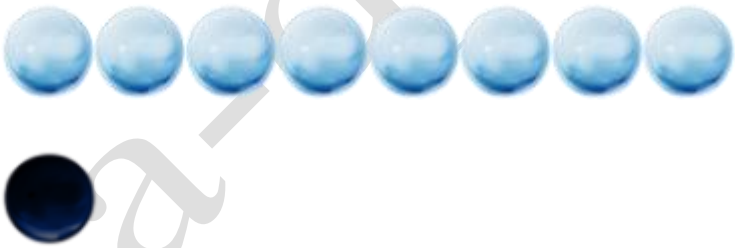

How many more marbles does the first group have?

The answer is: _____

---

a-quiz.com

Take This Quiz Online:

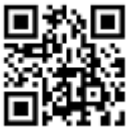

a-quiz.com

a-quiz.com

Compare Numbers (Comparing how many more or fewer Quiz)

Quiz 5

---

1)

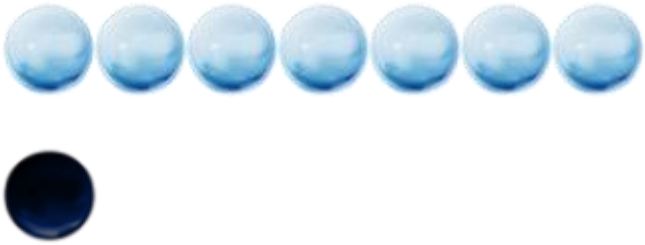

How many more marbles does the first group have?

The answer is: _____

---

2)

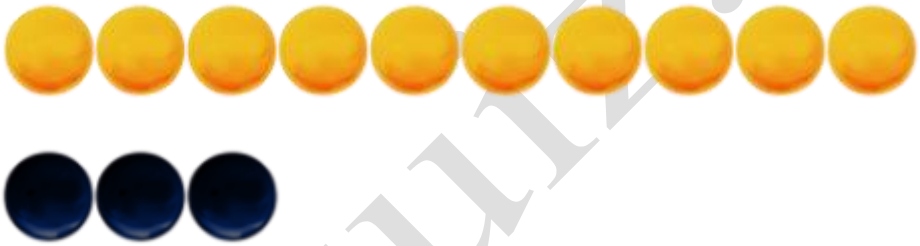

How many fewer marbles does the second group have?

The answer is: _____

---

3)

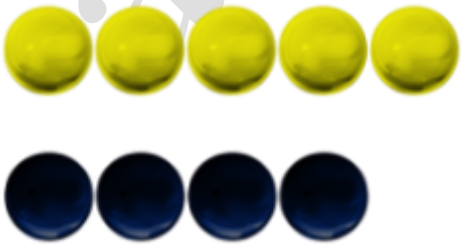

How many fewer marbles does the second group have?

The answer is: _____

---

a-quiz.com

4)

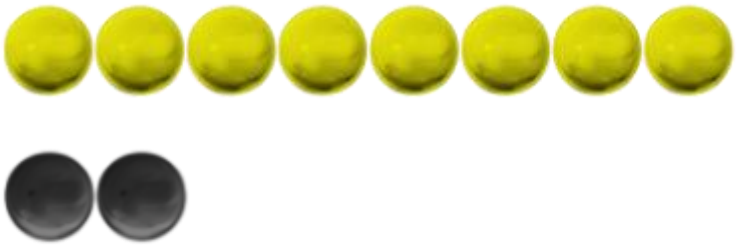

How many fewer marbles does the second group have?

The answer is: _____

---

5)

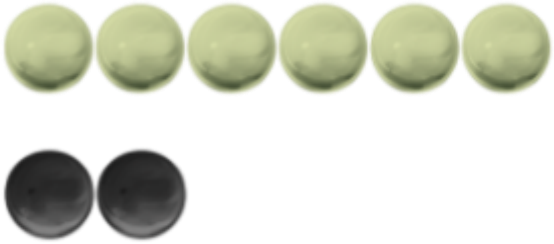

How many more marbles does the first group have?

The answer is: _____

---

6)

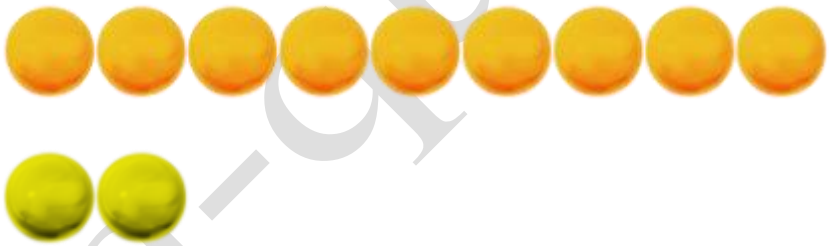

How many more marbles does the first group have?

The answer is: _____

---

7)

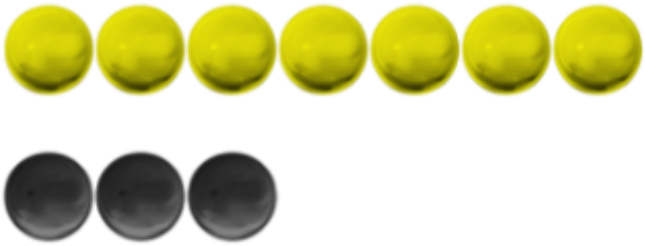

How many more marbles does the first group have?

The answer is: _____

a-quiz.com

8)

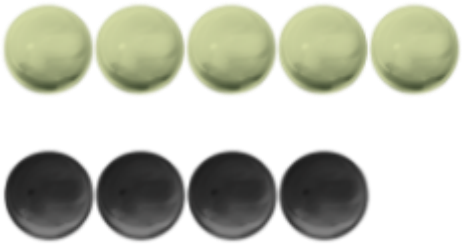

How many more marbles does the first group have?

The answer is: _____

9)

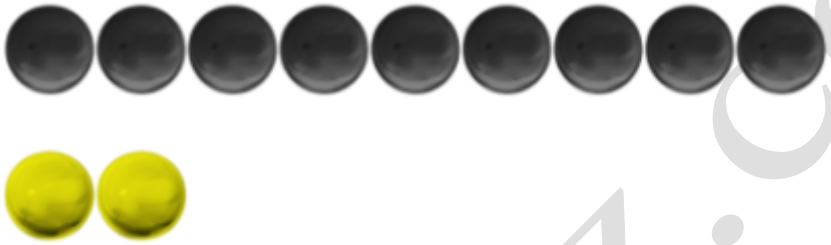

How many fewer marbles does the second group have?

The answer is: _____

10)

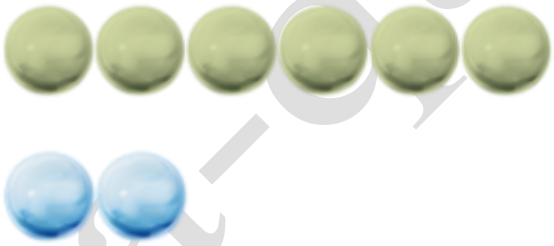

How many more marbles does the first group have?

The answer is: _____

a-quiz.com

Take This Quiz Online:

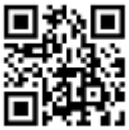

a-quiz.com

a-quiz.com

Compare Numbers (Comparing how many more or fewer Quiz)

Quiz 6

---

1)

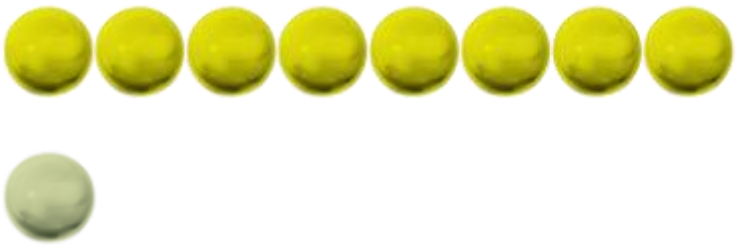

How many more marbles does the first group have?

The answer is: _____

---

2)

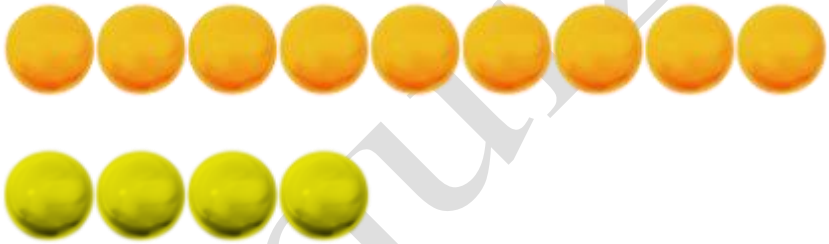

How many more marbles does the first group have?

The answer is: _____

---

3)

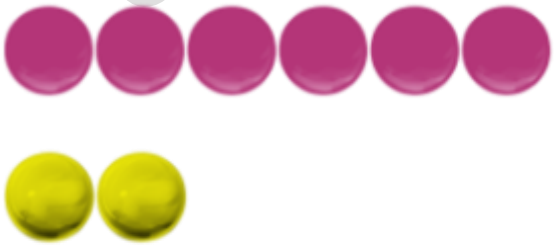

How many more marbles does the first group have?

The answer is: _____

---

a-quiz.com

4)

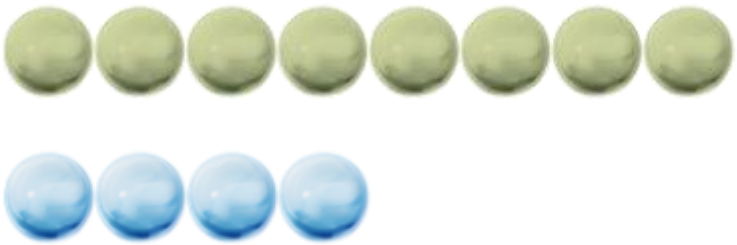

How many more marbles does the first group have?

The answer is: _____

---

5)

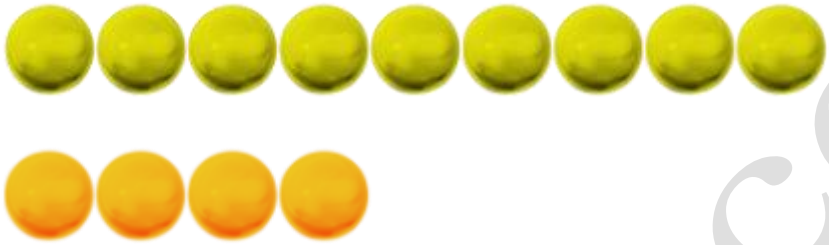

How many fewer marbles does the second group have?

The answer is: _____

---

6)

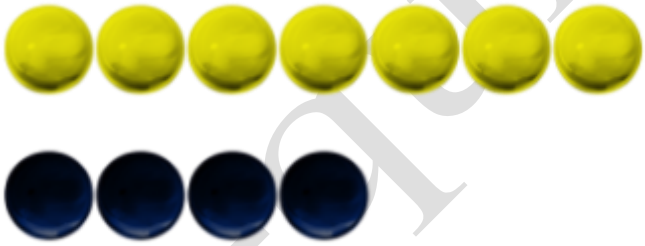

How many more marbles does the first group have?

The answer is: _____

---

7)

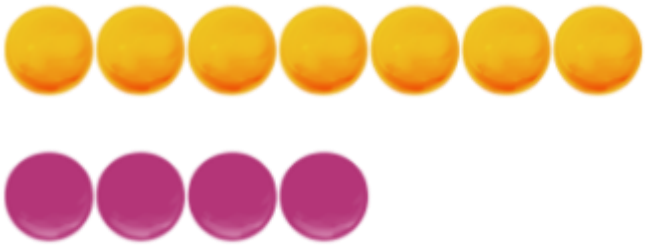

How many more marbles does the first group have?

The answer is: _____

---

a-quiz.com

8)

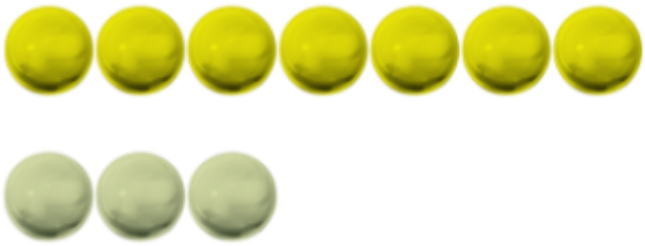

How many fewer marbles does the second group have?

The answer is: _____

---

9)

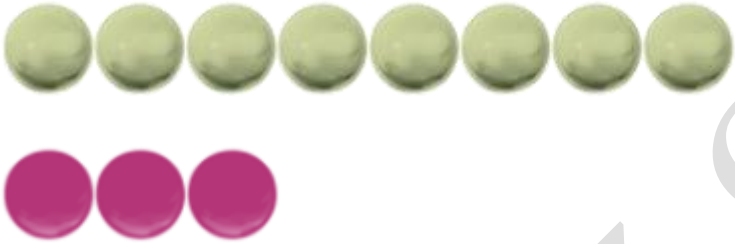

How many more marbles does the first group have?

The answer is: _____

---

10)

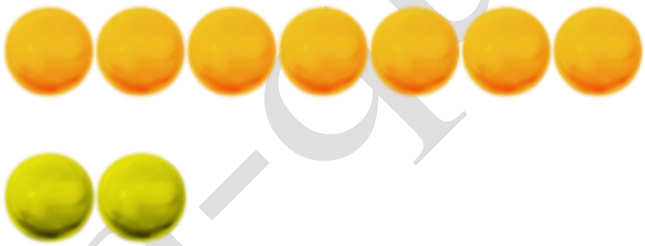

How many more marbles does the first group have?

The answer is: _____

---

a-quiz.com

Take This Quiz Online:

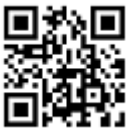

a-quiz.com

a-quiz.com

Compare Numbers (Comparing how many more or fewer Quiz)

Quiz 7

---

1)

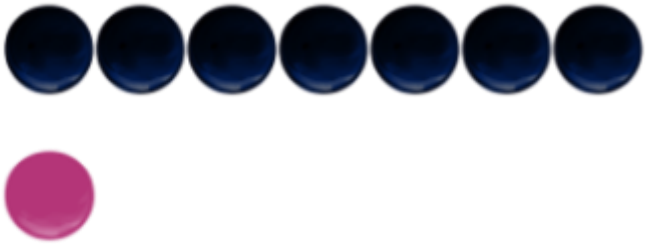

How many fewer marbles does the second group have?

The answer is: _____

---

2)

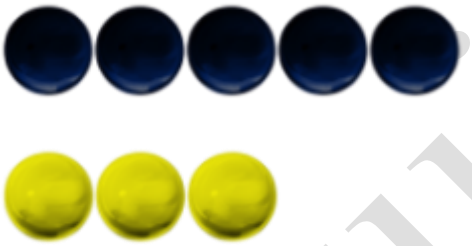

How many fewer marbles does the second group have?

The answer is: _____

---

3)

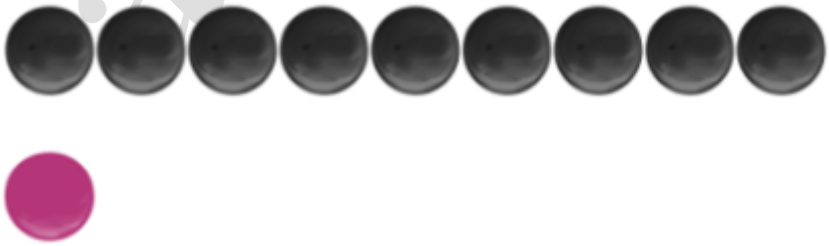

How many more marbles does the first group have?

The answer is: _____

---

a-quiz.com

4)

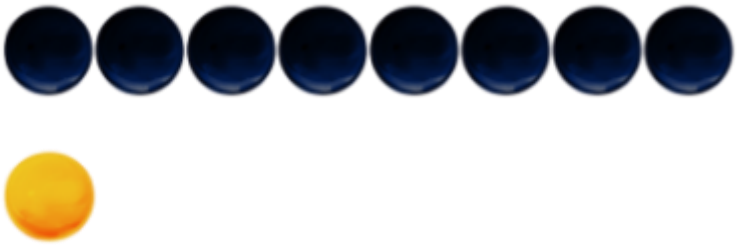

How many fewer marbles does the second group have?

The answer is: _____

---

5)

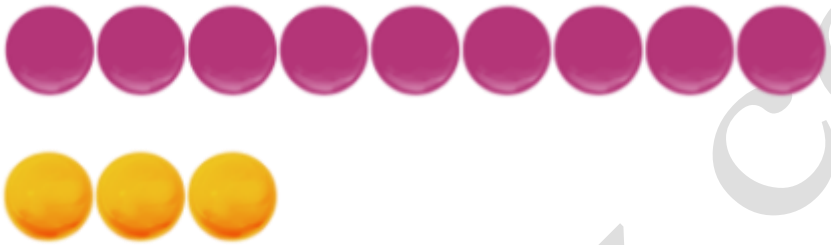

How many fewer marbles does the second group have?

The answer is: _____

---

6)

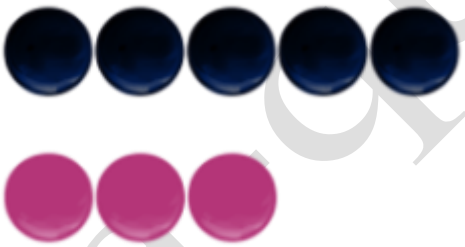

How many more marbles does the first group have?

The answer is: _____

---

7)

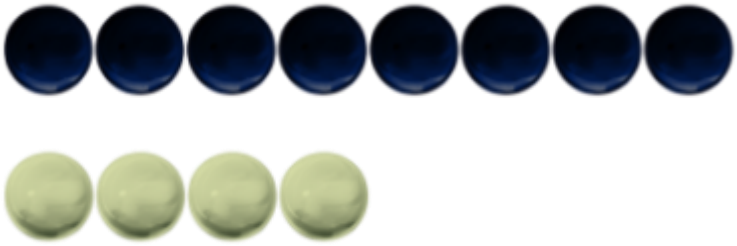

How many fewer marbles does the second group have?

The answer is: _____

aquiz.com

8)

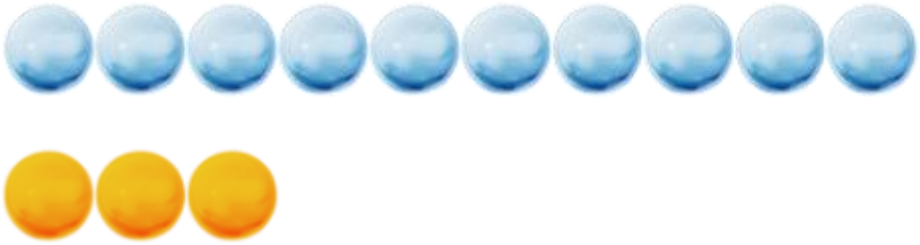

How many fewer marbles does the second group have?

The answer is: _____

9)

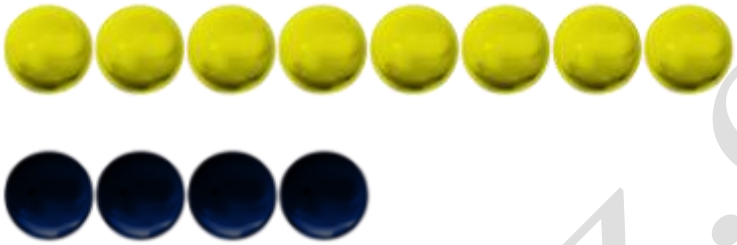

How many more marbles does the first group have?

The answer is: _____

10)

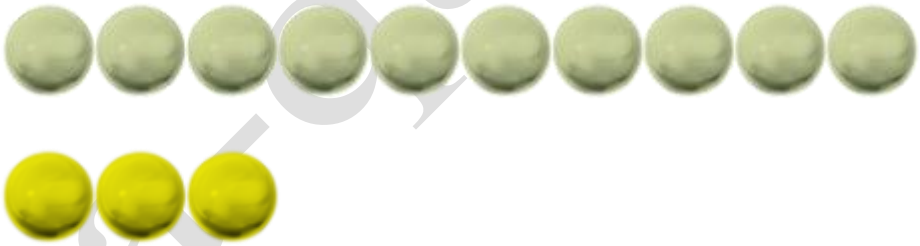

How many fewer marbles does the second group have?

The answer is: _____

a-quiz.com

Take This Quiz Online:

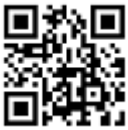

a-quiz.com

Compare Numbers (Comparing how many more or fewer Quiz)

Quiz 8

---

1)

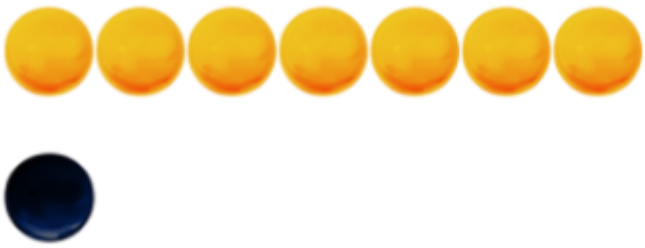

How many fewer marbles does the second group have?

The answer is: _____

---

2)

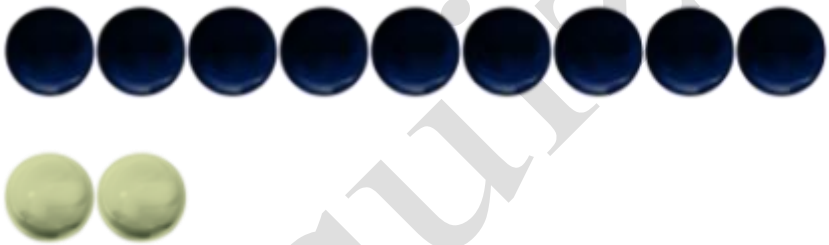

How many fewer marbles does the second group have?

The answer is: _____

---

3)

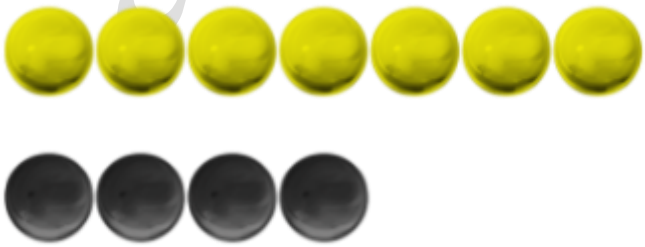

How many more marbles does the first group have?

The answer is: _____

---

a-quiz.com

4)

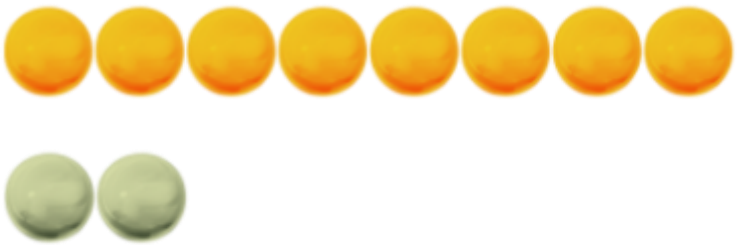

How many fewer marbles does the second group have?

The answer is: _____

5)

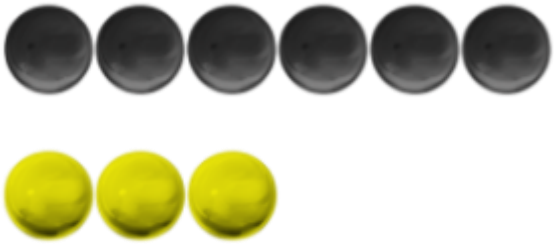

How many fewer marbles does the second group have?

The answer is: _____

6)

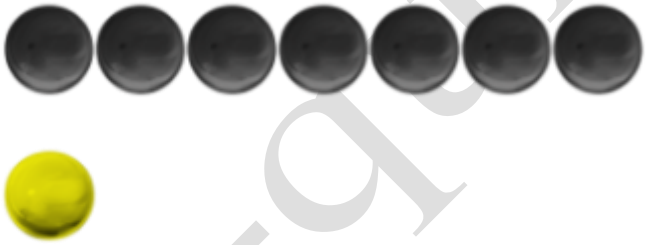

How many fewer marbles does the second group have?

The answer is: _____

7)

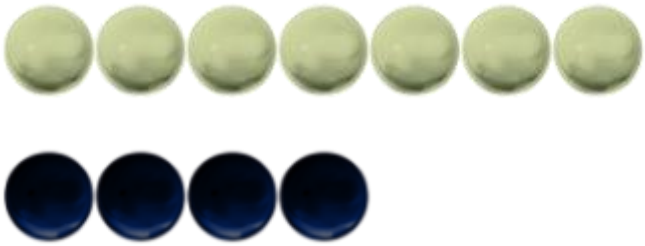

How many fewer marbles does the second group have?

The answer is: _____

a-quiz.com

8)

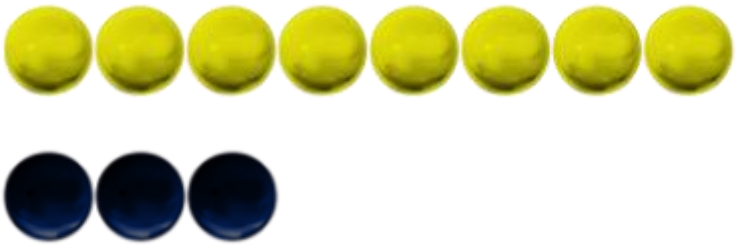

How many more marbles does the first group have?

The answer is: _____

---

9)

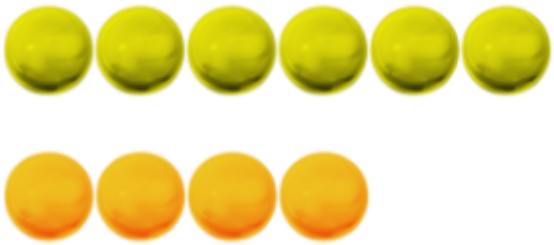

How many more marbles does the first group have?

The answer is: _____

---

10)

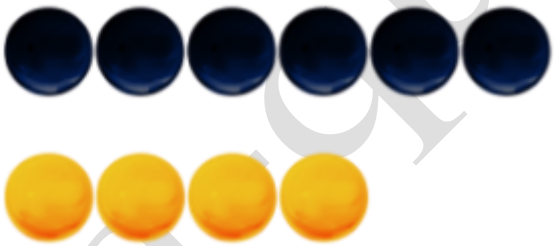

How many more marbles does the first group have?

The answer is: _____

---

a-quiz.com

Take This Quiz Online:

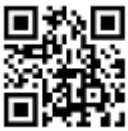

a-quiz.com

a-quiz.com

Compare Numbers (Comparing how many more or fewer Quiz)

Quiz 9

---

1)

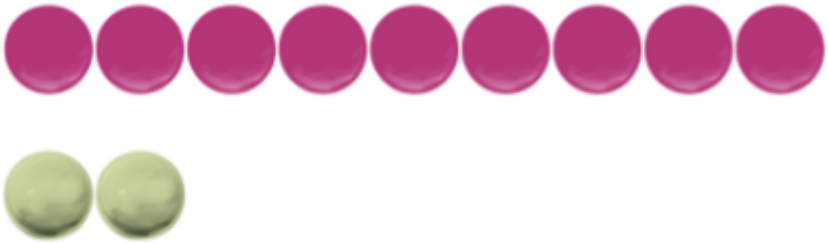

How many fewer marbles does the second group have?

The answer is: _____

---

2)

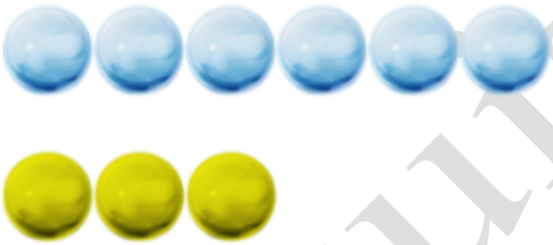

How many more marbles does the first group have?

The answer is: _____

---

3)

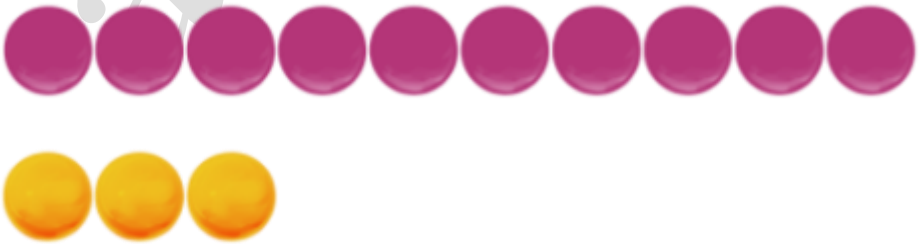

How many more marbles does the first group have?

The answer is: _____

---

a-quiz.com

4)

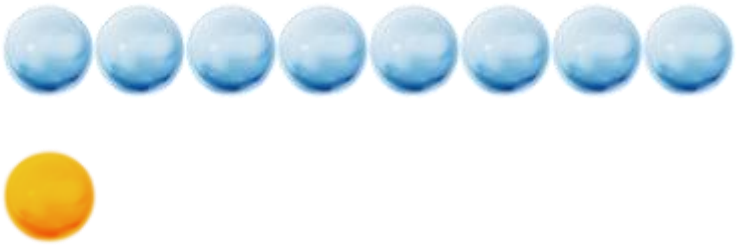

How many fewer marbles does the second group have?

The answer is: _____

---

5)

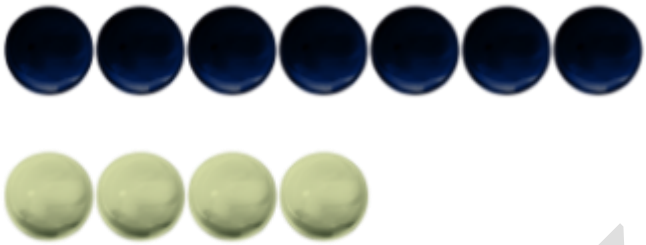

How many fewer marbles does the second group have?

The answer is: _____

---

6)

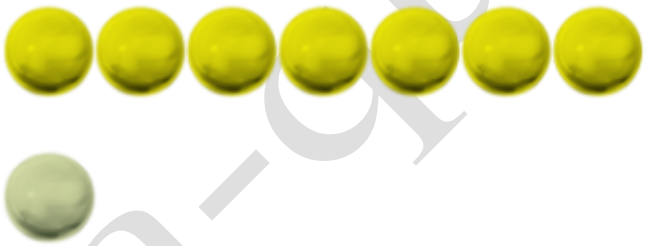

How many more marbles does the first group have?

The answer is: _____

---

7)

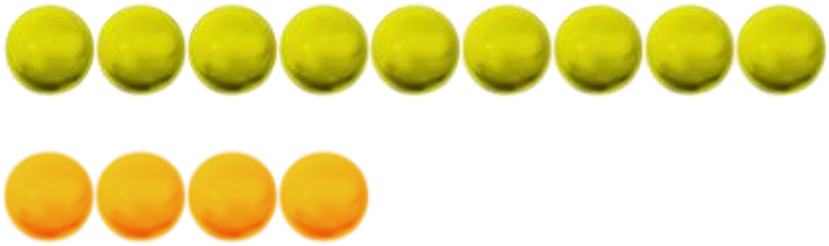

How many fewer marbles does the second group have?

The answer is: _____

a-quiz.com

8)

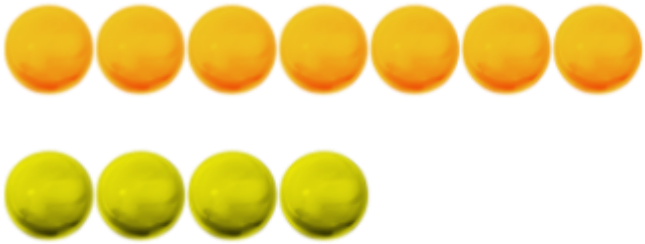

How many more marbles does the first group have?

The answer is: _____

9)

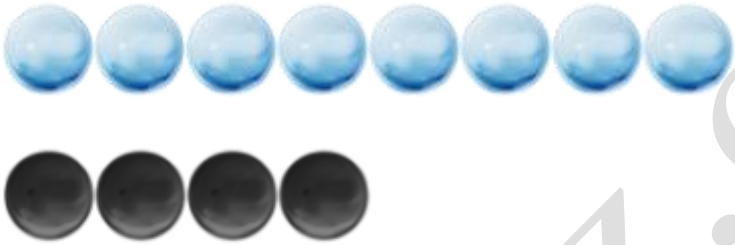

How many more marbles does the first group have?

The answer is: _____

10)

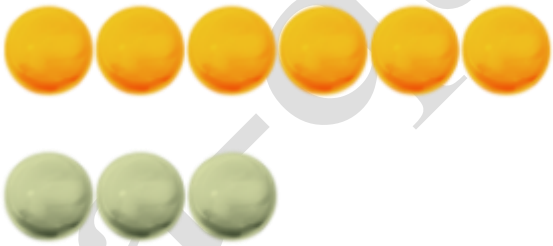

How many fewer marbles does the second group have?

The answer is: _____

a-quiz.com

Take This Quiz Online:

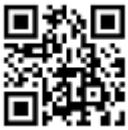

a-quiz.com

a-quiz.com

Compare Numbers (Comparing how many more or fewer Quiz)

Quiz 10

---

1)

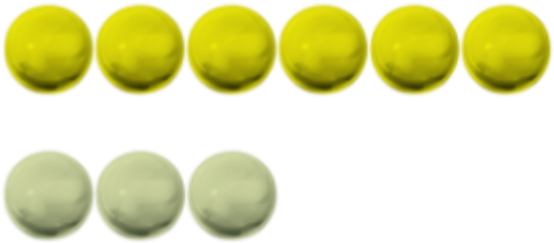

How many more marbles does the first group have?

The answer is: _____

---

2)

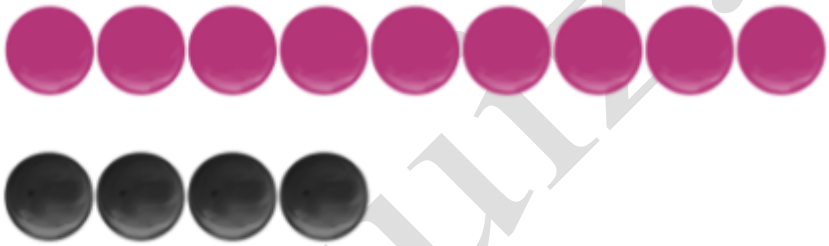

How many more marbles does the first group have?

The answer is: _____

---

3)

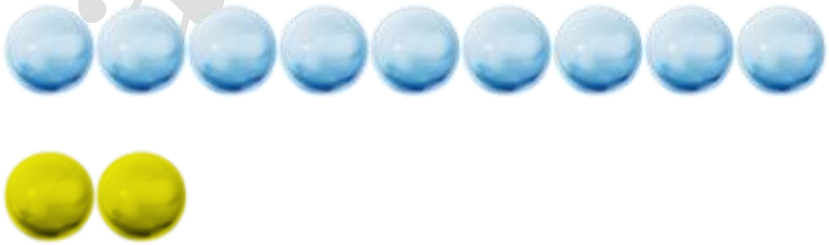

How many more marbles does the first group have?

The answer is: _____

---

a-quiz.com

4)

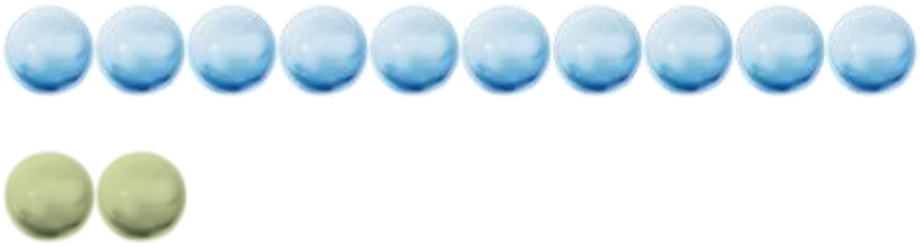

How many fewer marbles does the second group have?

The answer is: _____

---

5)

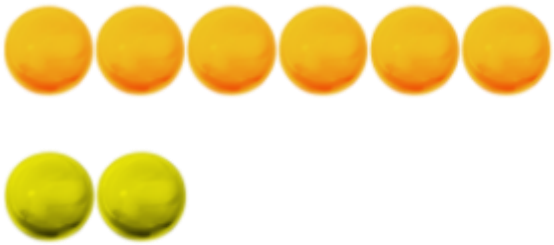

How many more marbles does the first group have?

The answer is: _____

---

6)

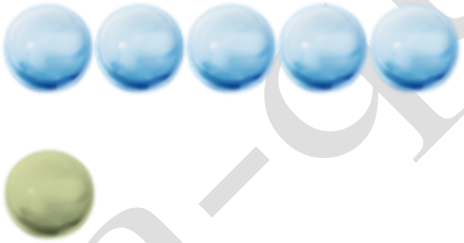

How many more marbles does the first group have?

The answer is: _____

---

7)

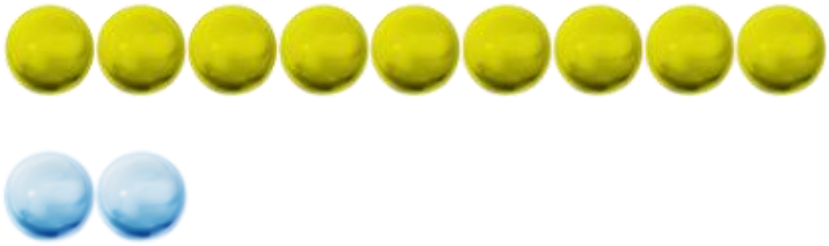

How many fewer marbles does the second group have?

The answer is: _____

a-quiz.com

8)

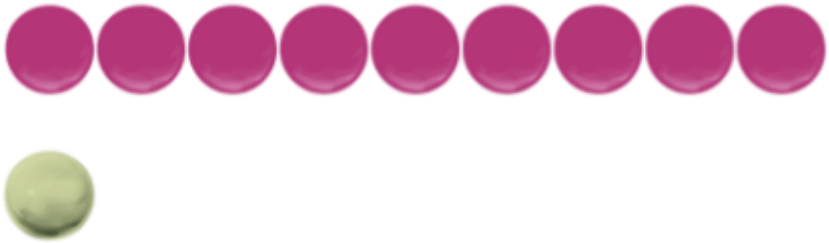

How many fewer marbles does the second group have?

The answer is: _____

9)

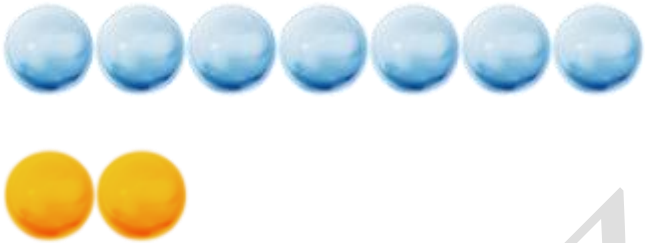

How many more marbles does the first group have?

The answer is: _____

10)

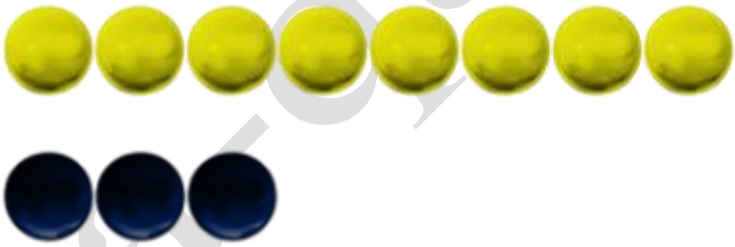

How many more marbles does the first group have?

The answer is: _____

a-quiz.com

Take This Quiz Online:

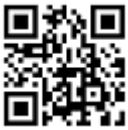

a-quiz.com

a-quiz.com

Compare Numbers (Comparing how many more or fewer Quiz)

Quiz 1 Answers:
1) 6
2) 3
3) 2
4) 4
5) 7
6) 8
7) 2
8) 4
9) 5
10) 2

Quiz 2 Answers:
1) 2
2) 2
3) 8
4) 7
5) 5
6) 7
7) 4
8) 7
9) 2
10) 6

Quiz 3 Answers:
1) 4
2) 6
3) 2
4) 3
5) 6
6) 9
7) 2
8) 2
9) 5
10) 6

Quiz 4 Answers:
1) 9
2) 6
3) 4
4) 2
5) 4
6) 6
7) 3
8) 2
9) 4
10) 7

Quiz 5 Answers:
1) 6
2) 7
3) 1
4) 6
5) 4
6) 7
7) 4
8) 1
9) 7
10) 4

Quiz 6 Answers:
1) 7
2) 5
3) 4
4) 4
5) 5
6) 3
7) 3
8) 4
9) 5
10) 5

Quiz 7 Answers:
1) 6
2) 2
3) 8
4) 7
5) 6
6) 2
7) 4
8) 7
9) 4
10) 7

Quiz 8 Answers:
1) 6
2) 7
3) 3
4) 6
5) 3
6) 6
7) 3
8) 5
9) 2
10) 2

Quiz 9 Answers:
1) 7
2) 3
3) 7
4) 7
5) 3
6) 6
7) 5
8) 3
9) 4
10) 3

Quiz 10 Answers:
1) 3
2) 5
3) 7
4) 8
5) 4
6) 4
7) 7
8) 8
9) 5
10) 5

a-quiz.com