a-quiz.com

Compare Numbers (How Many Fewer)

Quiz 1

---

1)

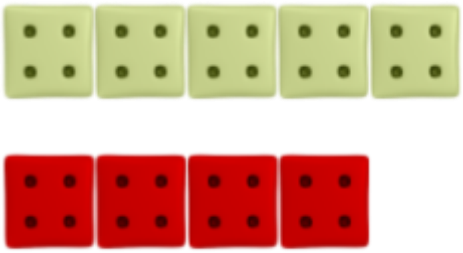

How many fewer cubes does the second group have?

---

2)

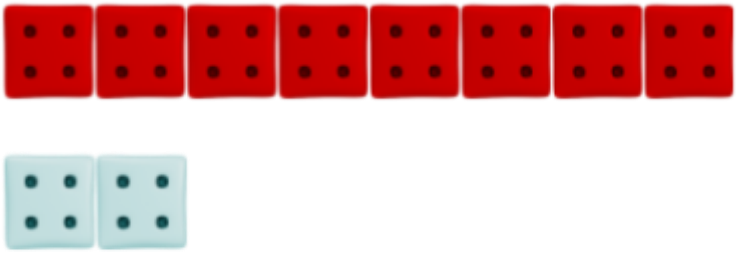

How many fewer cubes does the second group have?

---

3)

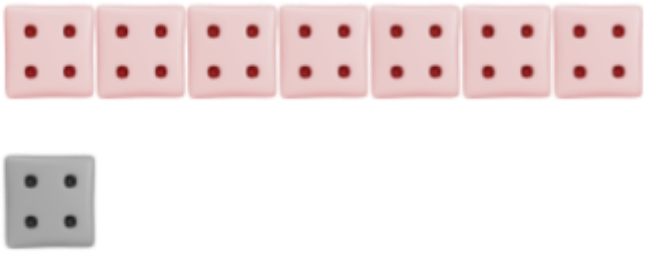

How many fewer cubes does the second group have?

---

4)

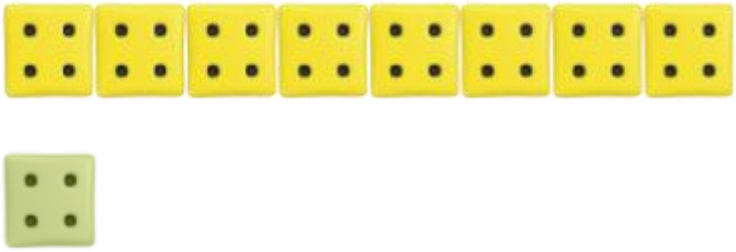

How many fewer cubes does the second group have?

5)

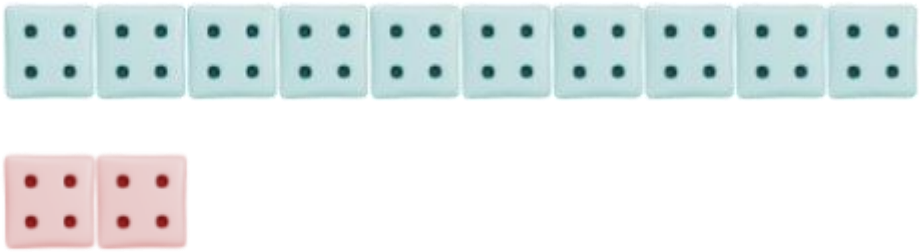

How many fewer cubes does the second group have?

6)

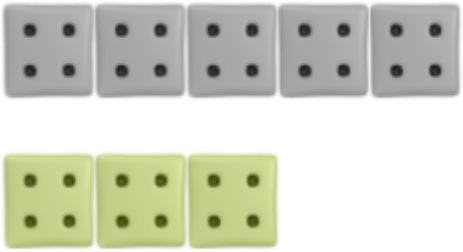

How many fewer cubes does the second group have?

7)

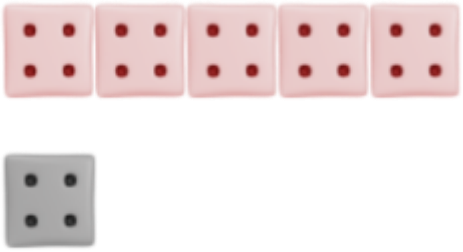

How many fewer cubes does the second group have?

8)

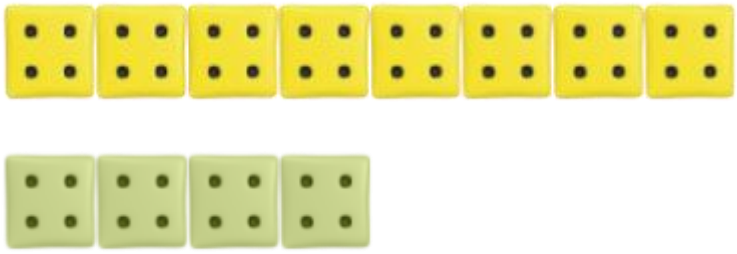

How many fewer cubes does the second group have?

---

9)

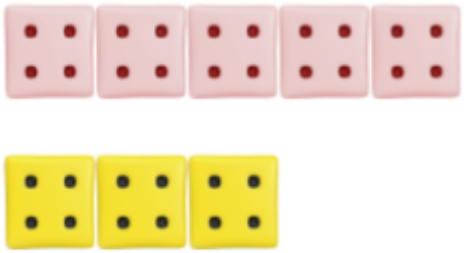

How many fewer cubes does the second group have?

---

10)

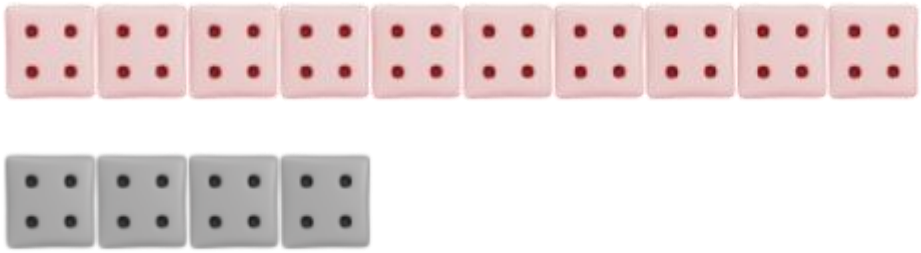

How many fewer cubes does the second group have?

---

a-quiz.com

Take This Quiz Online:

Compare Numbers (How Many Fewer)

Quiz 2

---

1)

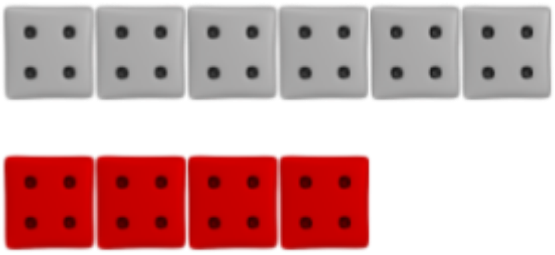

How many fewer cubes does the second group have?

---

2)

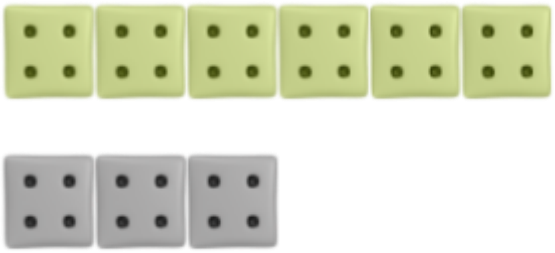

How many fewer cubes does the second group have?

---

3)

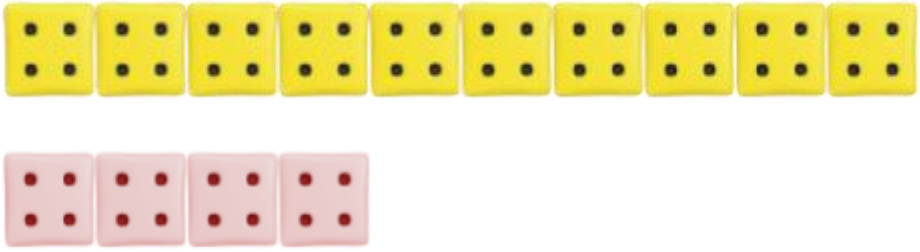

How many fewer cubes does the second group have?

---

4)

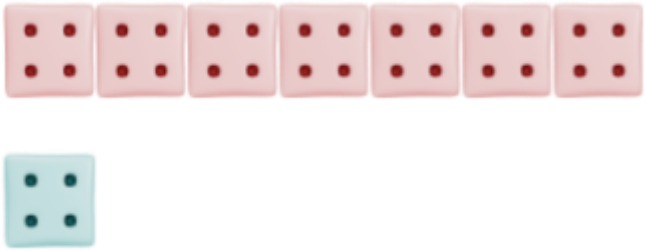

How many fewer cubes does the second group have?

5)

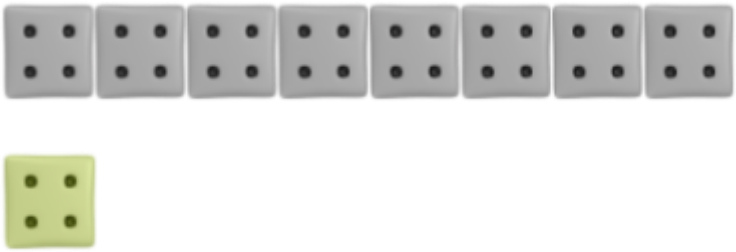

How many fewer cubes does the second group have?

6)

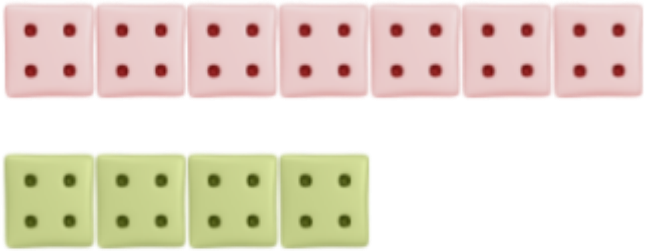

How many fewer cubes does the second group have?

7)

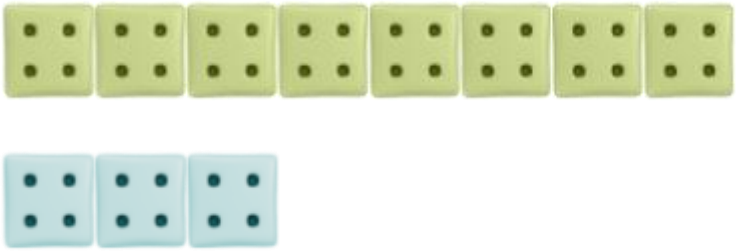

How many fewer cubes does the second group have?

8)

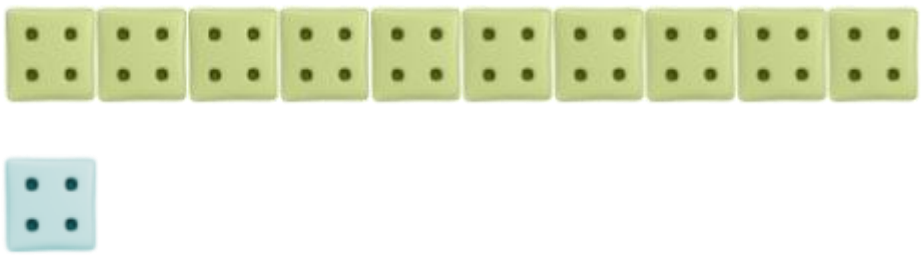

How many fewer cubes does the second group have?

---

9)

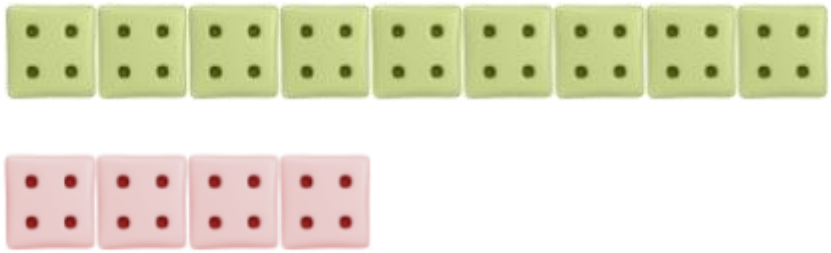

How many fewer cubes does the second group have?

---

10)

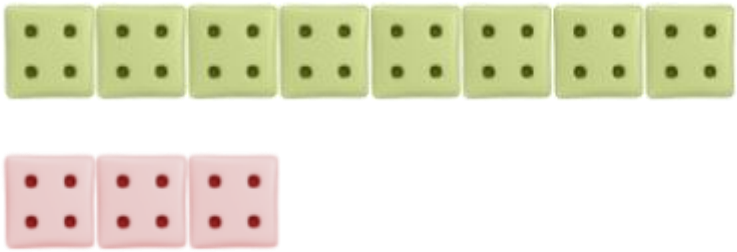

How many fewer cubes does the second group have?

---

a-quiz.com

Take This Quiz Online:

Compare Numbers (How Many Fewer)

Quiz 3

---

1)

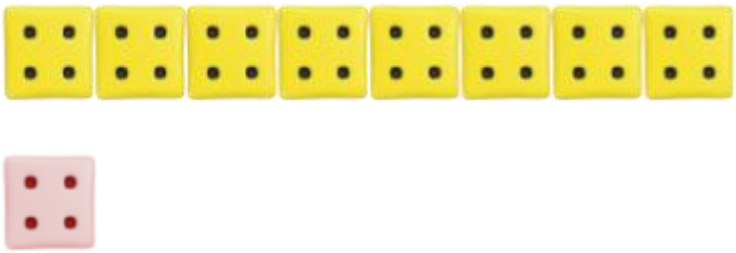

How many fewer cubes does the second group have?

---

2)

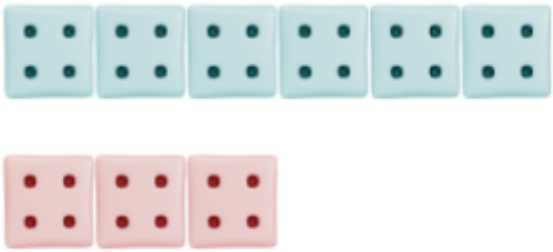

How many fewer cubes does the second group have?

---

3)

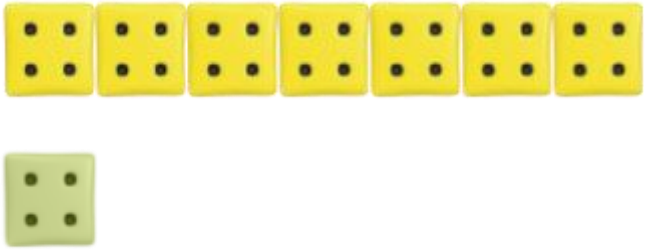

How many fewer cubes does the second group have?

---

4)

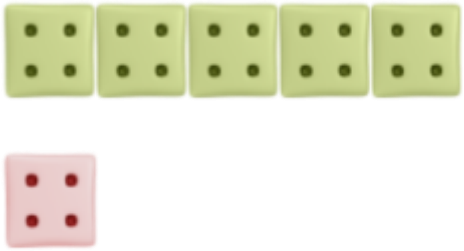

How many fewer cubes does the second group have?

5)

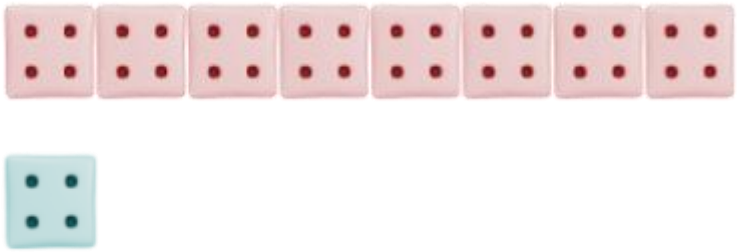

How many fewer cubes does the second group have?

6)

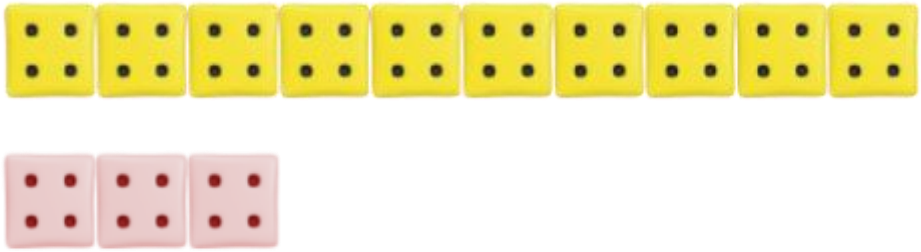

How many fewer cubes does the second group have?

7)

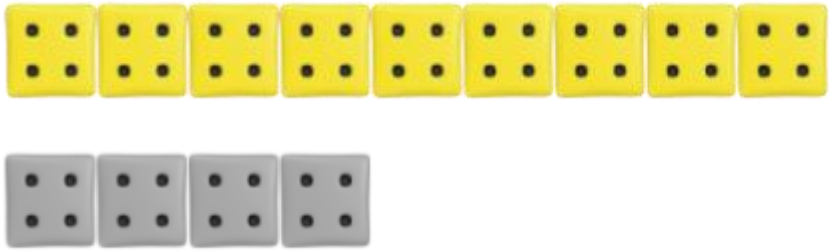

How many fewer cubes does the second group have?

8)

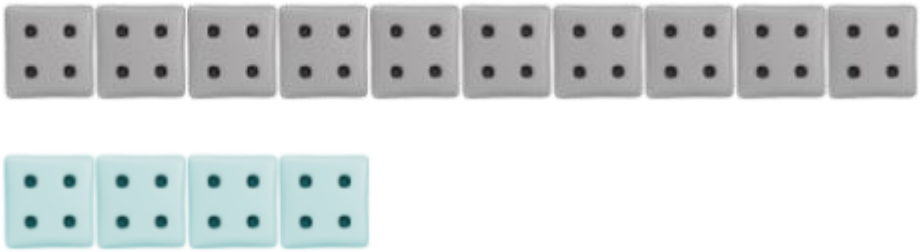

How many fewer cubes does the second group have?

---

9)

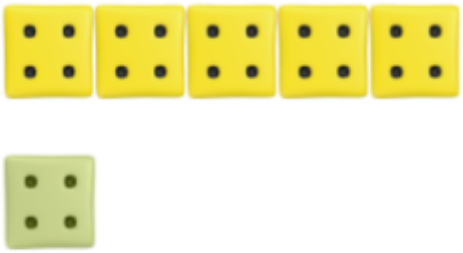

How many fewer cubes does the second group have?

---

10)

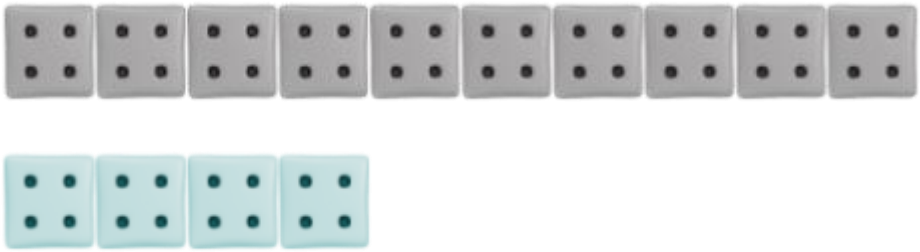

How many fewer cubes does the second group have?

---

a-quiz.com

Take This Quiz Online:

Compare Numbers (How Many Fewer)

Quiz 4

---

1)

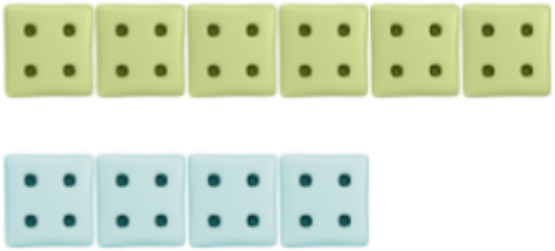

How many fewer cubes does the second group have?

---

2)

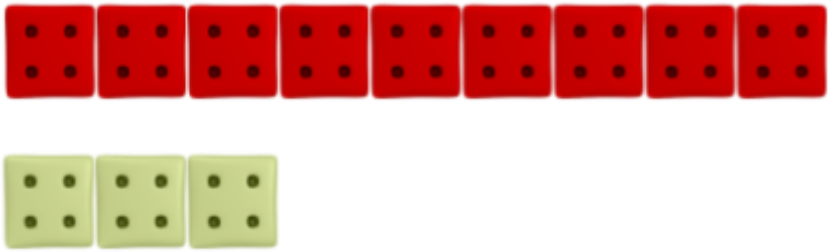

How many fewer cubes does the second group have?

---

3)

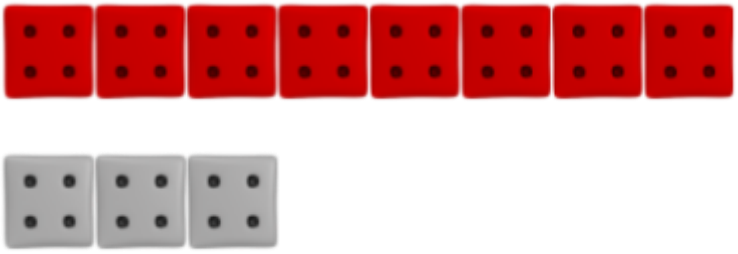

How many fewer cubes does the second group have?

---

4)

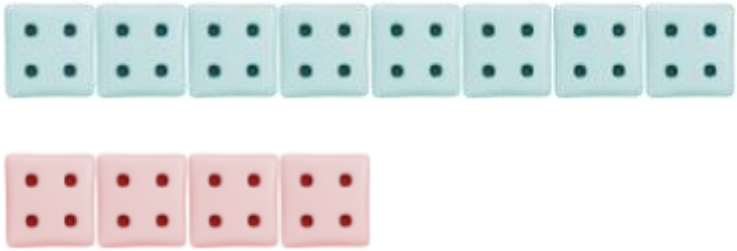

How many fewer cubes does the second group have?

5)

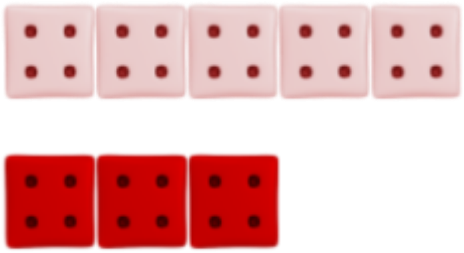

How many fewer cubes does the second group have?

6)

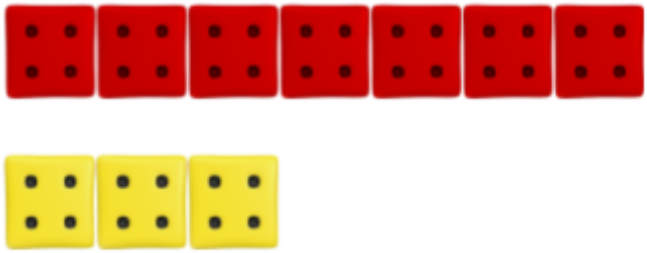

How many fewer cubes does the second group have?

7)

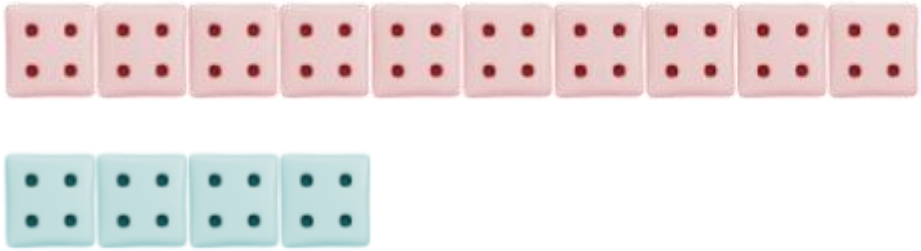

How many fewer cubes does the second group have?

8)

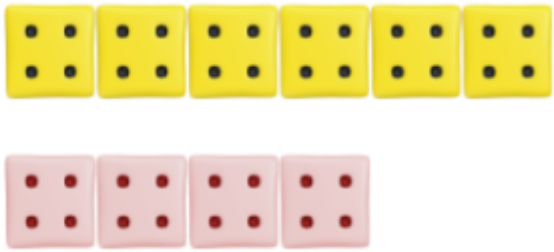

How many fewer cubes does the second group have?

---

9)

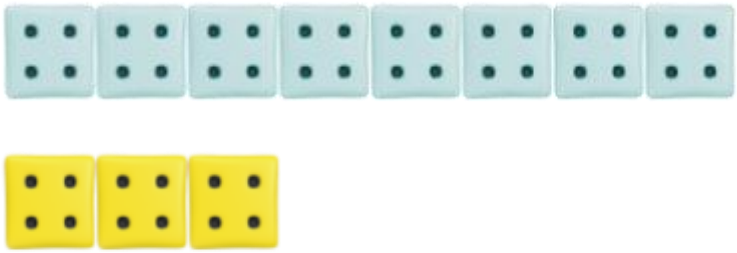

How many fewer cubes does the second group have?

---

10)

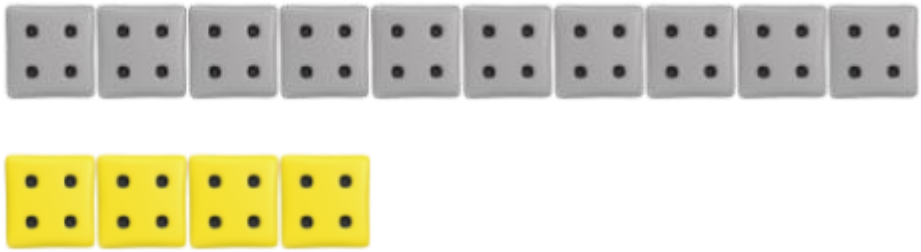

How many fewer cubes does the second group have?

---

a-quiz.com

Take This Quiz Online:

Compare Numbers (How Many Fewer)

Quiz 5

---

1)

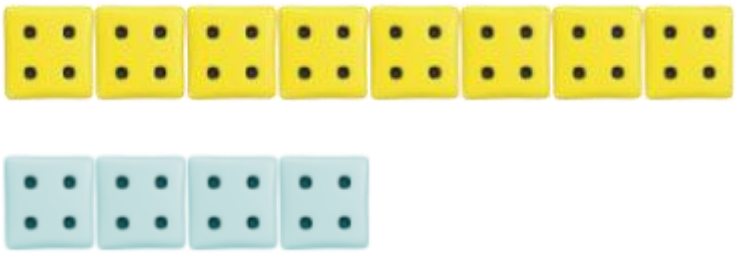

How many fewer cubes does the second group have?

---

2)

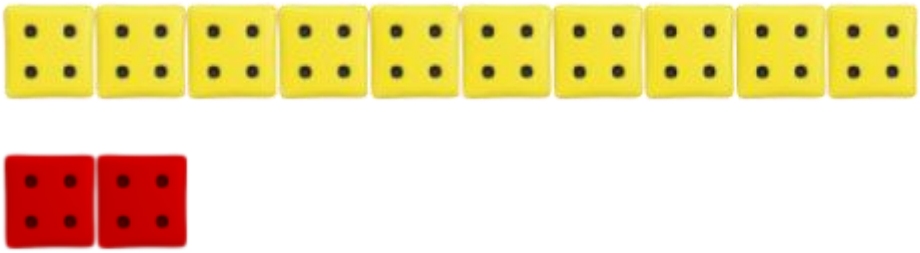

How many fewer cubes does the second group have?

---

3)

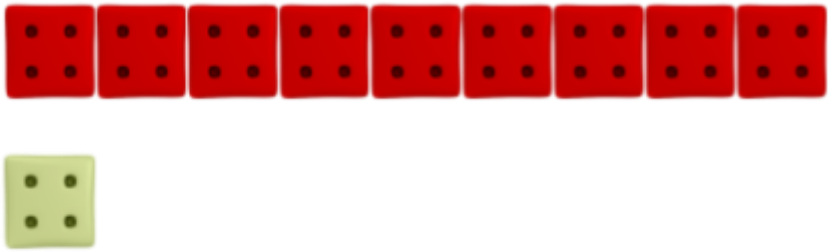

How many fewer cubes does the second group have?

---

4)

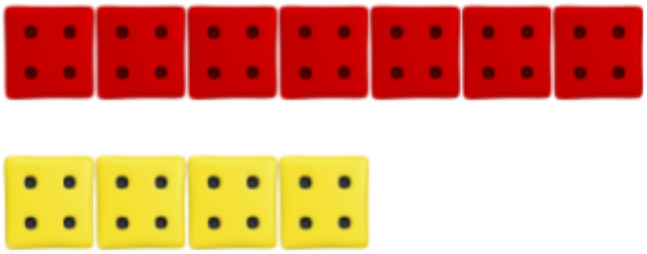

How many fewer cubes does the second group have?

5)

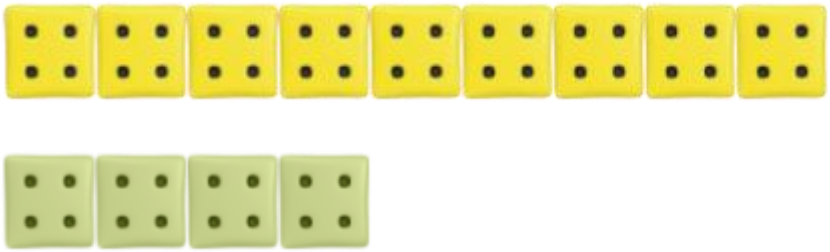

How many fewer cubes does the second group have?

6)

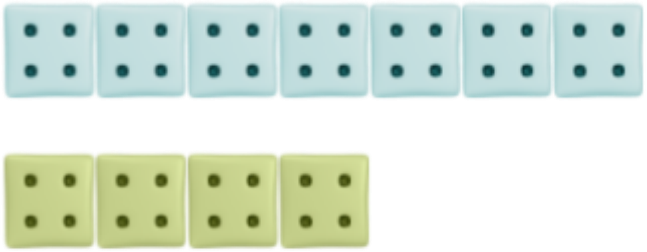

How many fewer cubes does the second group have?

7)

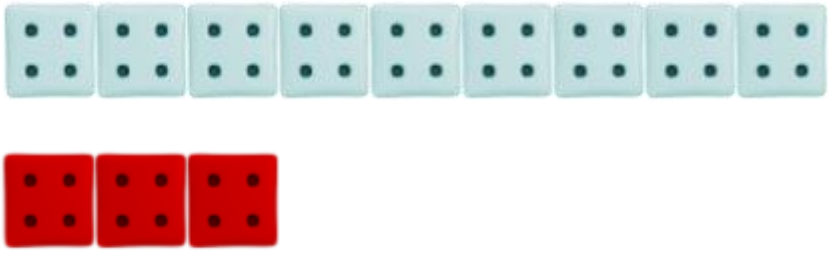

How many fewer cubes does the second group have?

8)

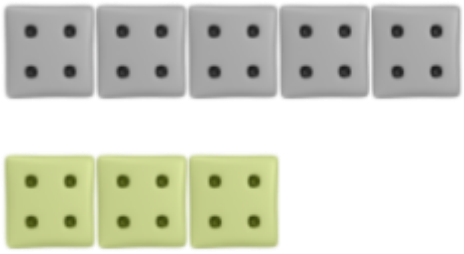

How many fewer cubes does the second group have?

---

9)

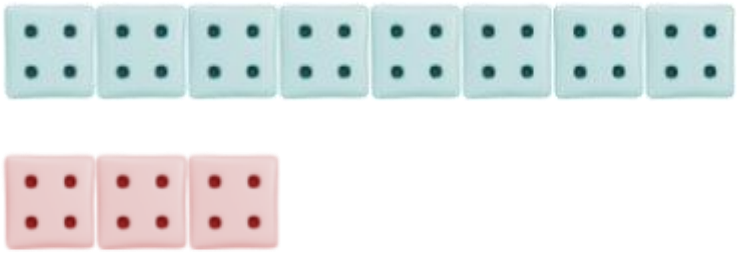

How many fewer cubes does the second group have?

---

10)

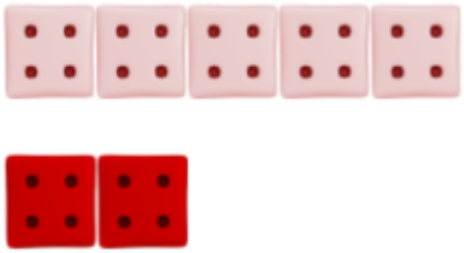

How many fewer cubes does the second group have?

---

a-quiz.com

Take This Quiz Online:

a-quiz.com

Compare Numbers (How Many Fewer)

Quiz 1 Answers:
1) 1
2) 6
3) 6
4) 7
5) 8
6) 2
7) 4
8) 4
9) 2
10) 6

Quiz 2 Answers:
1) 2
2) 3
3) 6
4) 6
5) 7
6) 3
7) 5
8) 9
9) 5
10) 5

Quiz 3 Answers:
1) 7
2) 3
3) 6
4) 4
5) 7
6) 7
7) 5
8) 6
9) 4
10) 6

Quiz 4 Answers:
1) 2
2) 6
3) 5
4) 4
5) 2
6) 4
7) 6
8) 2
9) 5
10) 6

Quiz 5 Answers:
1) 4
2) 8
3) 8
4) 3
5) 5
6) 3
7) 6
8) 2
9) 5
10) 3